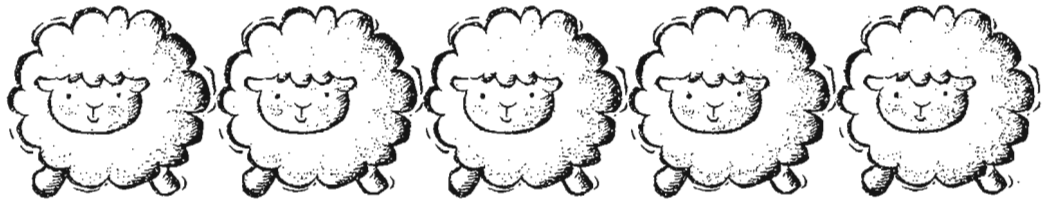

Where Have All The Sheep Gone?

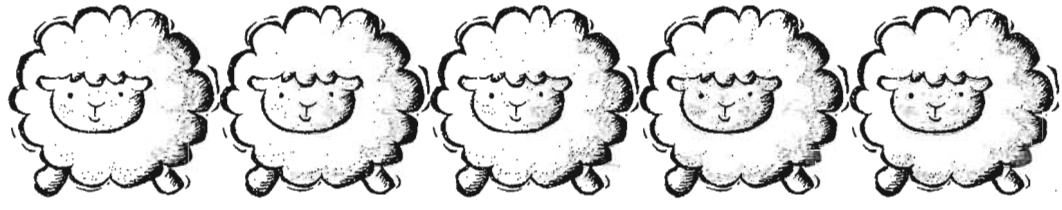

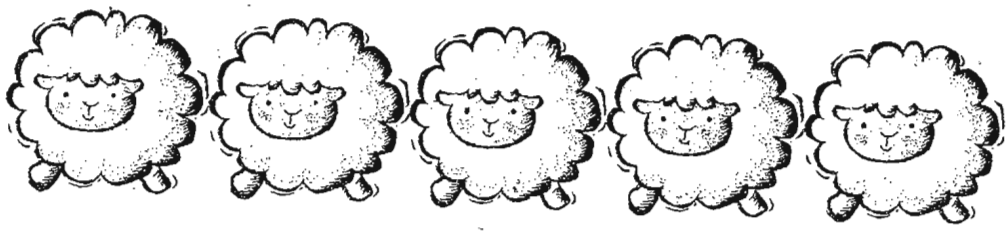

Where Have All The Sheep Gone?

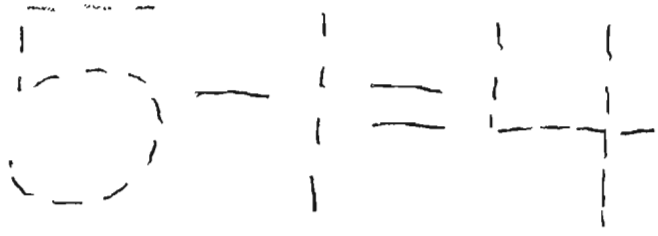

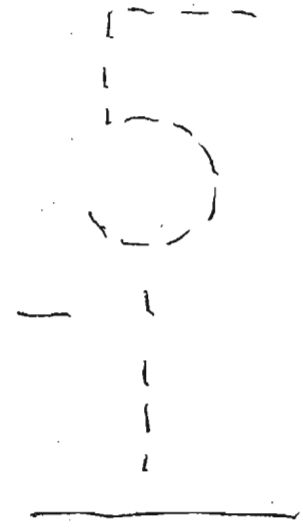

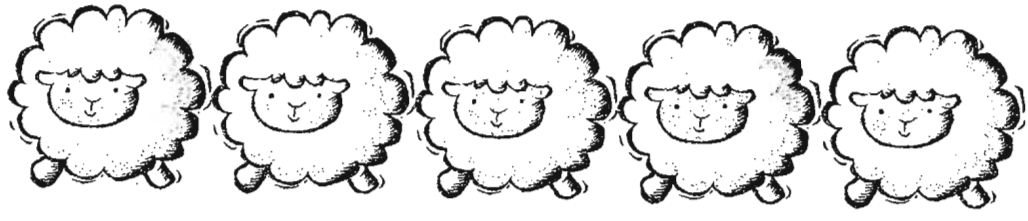

There were 5 sheep.
One disappeared.
That left 4.

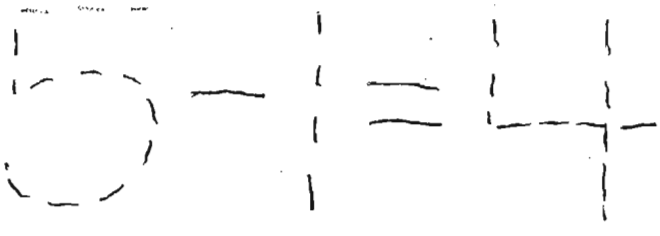

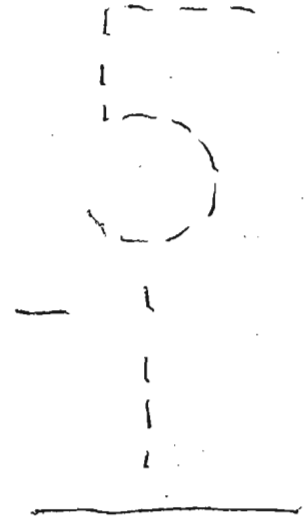

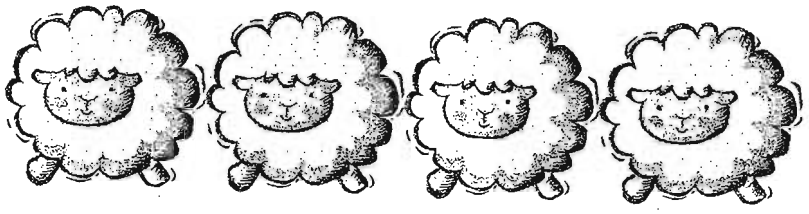

There were 5 sheep.
One disappeared.
That left 4.

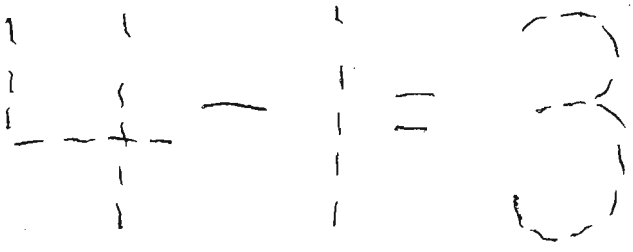

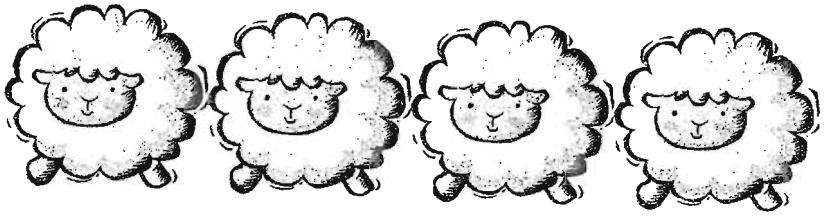

There were 4 sheep.
One disappeared.
That left 3.

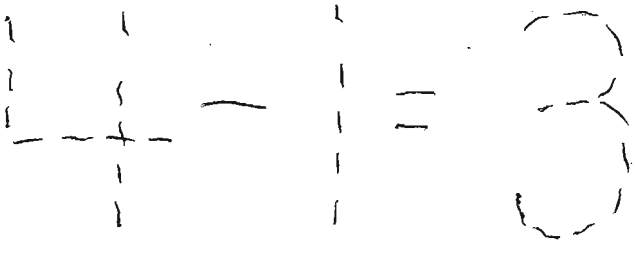

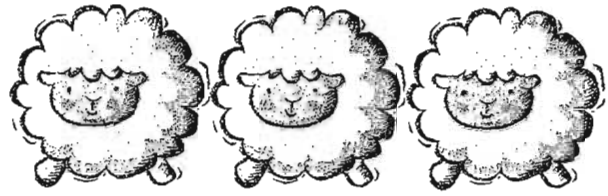

There were 4 sheep.
One disappeared.
That left 3.

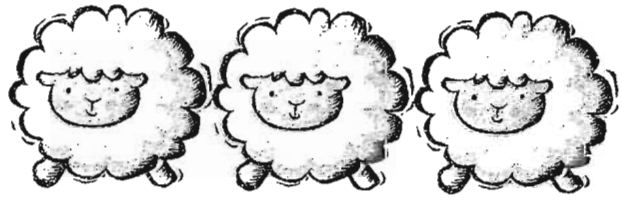

There were 3 sheep.
One disappeared.
That left 2.

3 − 1 = 2

$$\begin{array}{r} 3 \\ -\ 1 \\ \hline \end{array}$$

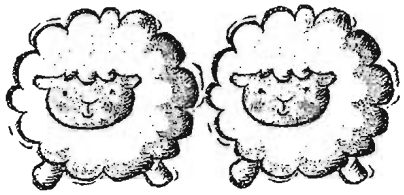

There were 3 sheep.
One disappeared.
That left 2.

3 − 1 = 2

$$\begin{array}{r} 3 \\ -\ 1 \\ \hline \end{array}$$

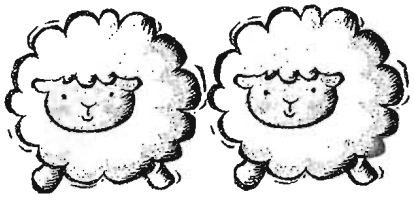

There were 2 sheep.
One disappeared.
That left 1.

2 − 1 =

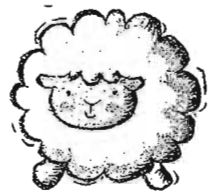

There were 2 sheep.
One disappeared.
That left 1.

2 − 1 =

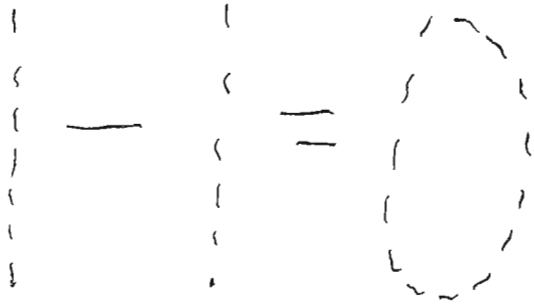

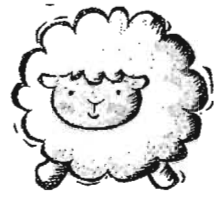

There was 1 sheep.
She disappeared. That left 0.
Where have all the sheep gone?

There was 1 sheep.
She disappeared. That left 0.
Where have all the sheep gone?

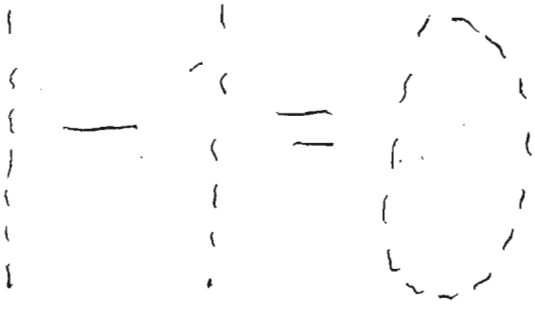

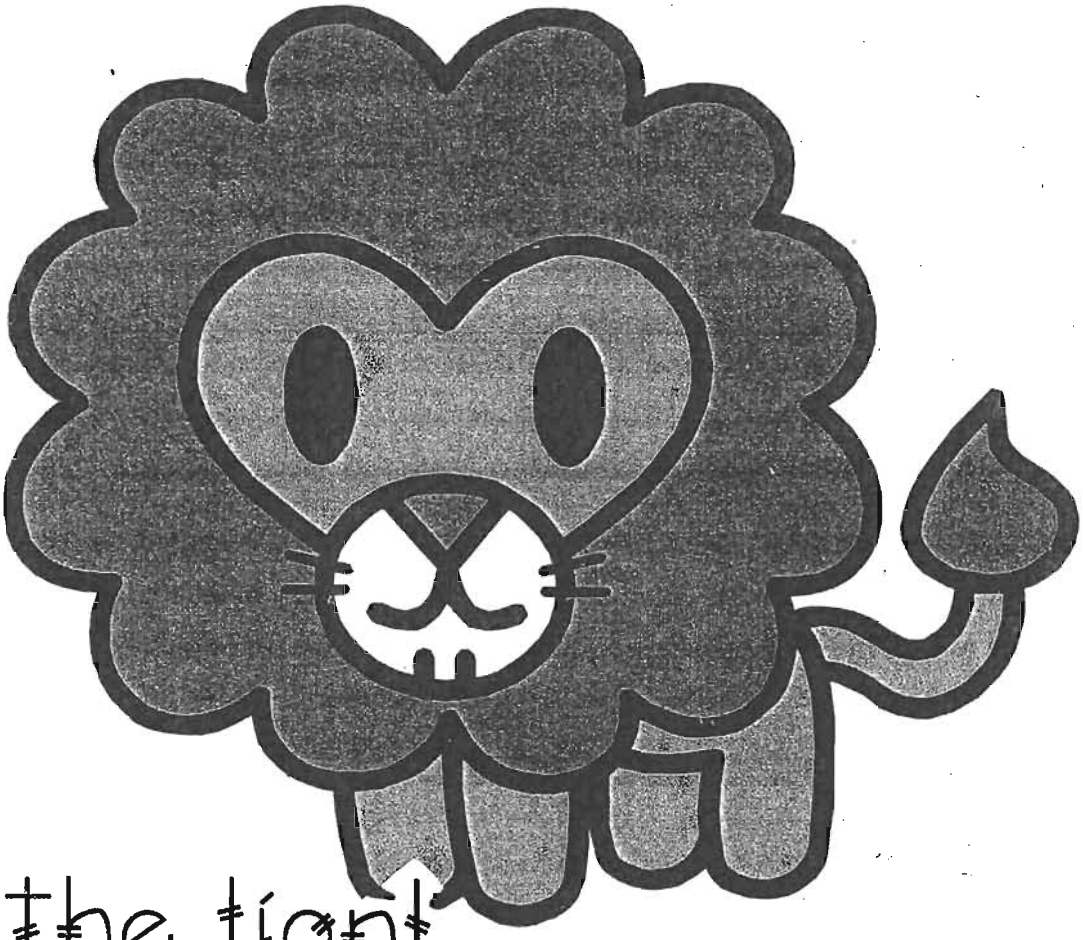

Ask the tion!

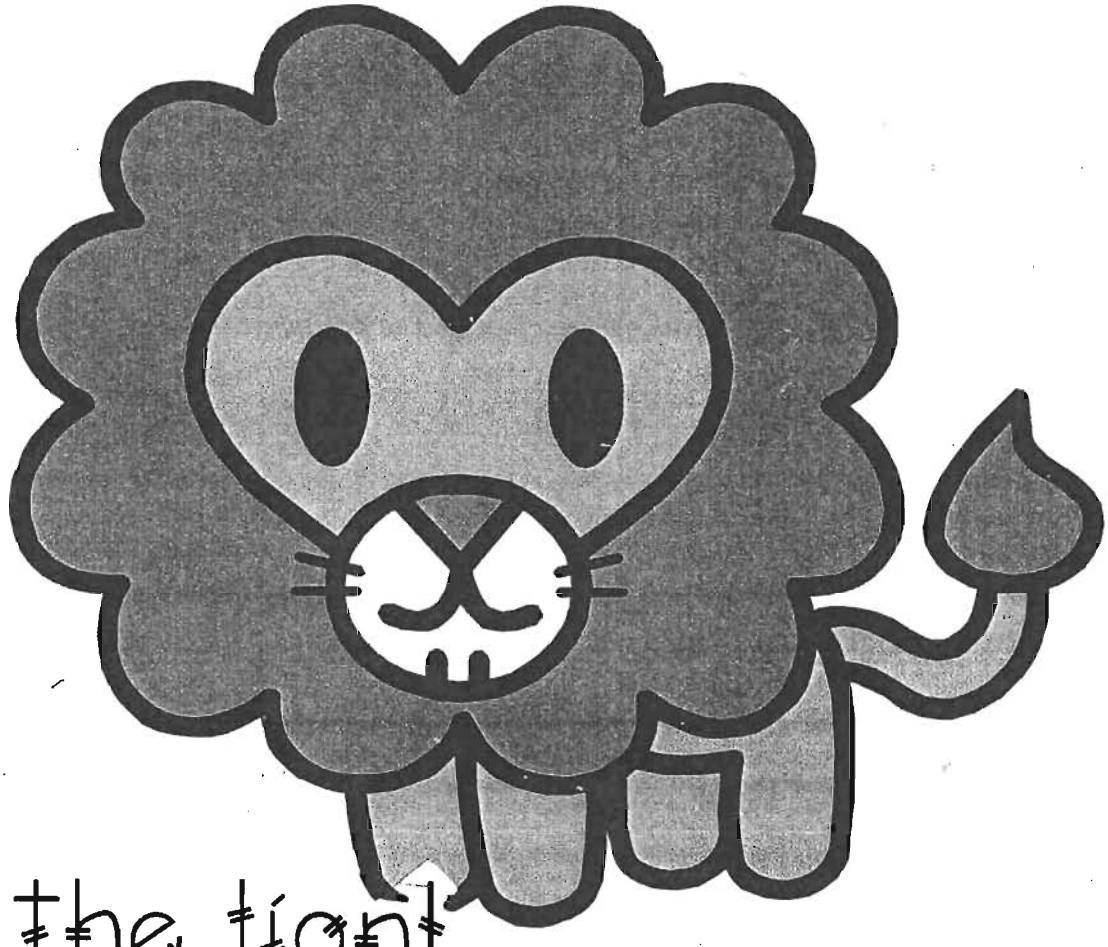

Ask the tion!