Where Did The Butterflies Go?

©TeachWithMe.com

Where Did The Butterflies Go?

©TeachWithMe.com

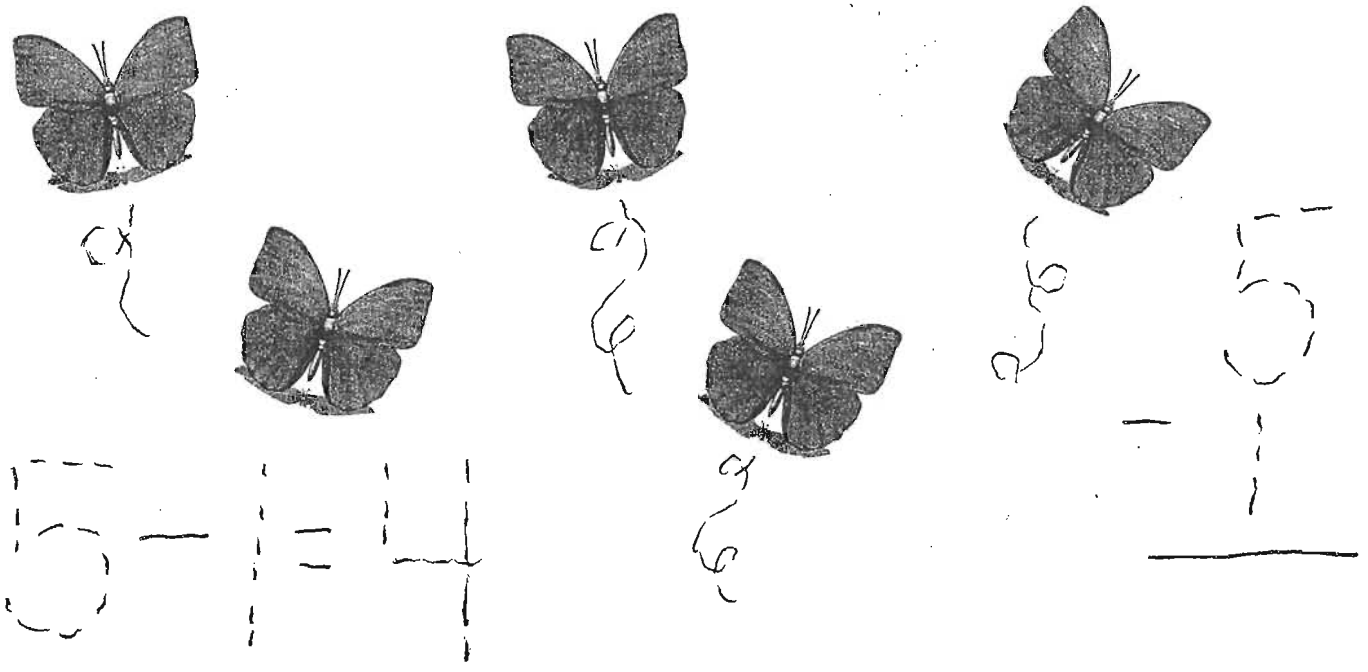

5 butterflies flying in the garden. One took off.
That left 4 butterflies flying in the garden.

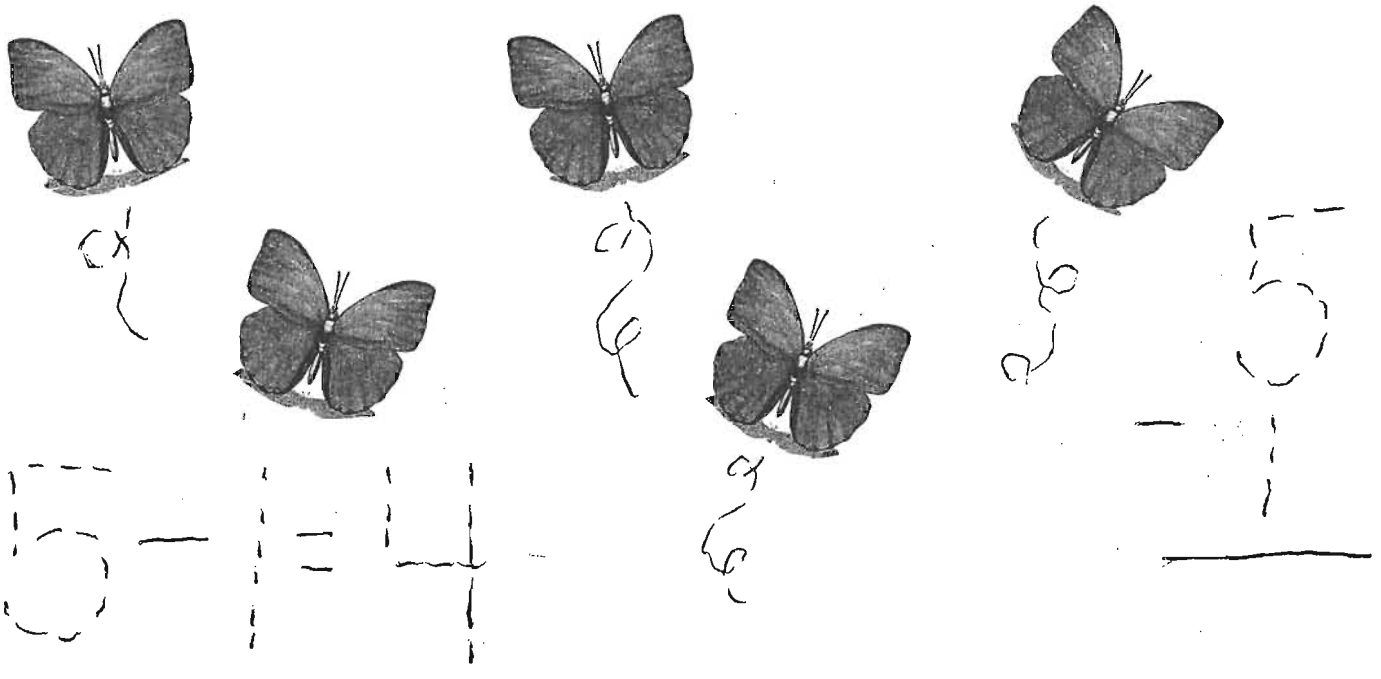

5 butterflies flying in the garden. One took off.
That left 4 butterflies flying in the garden.

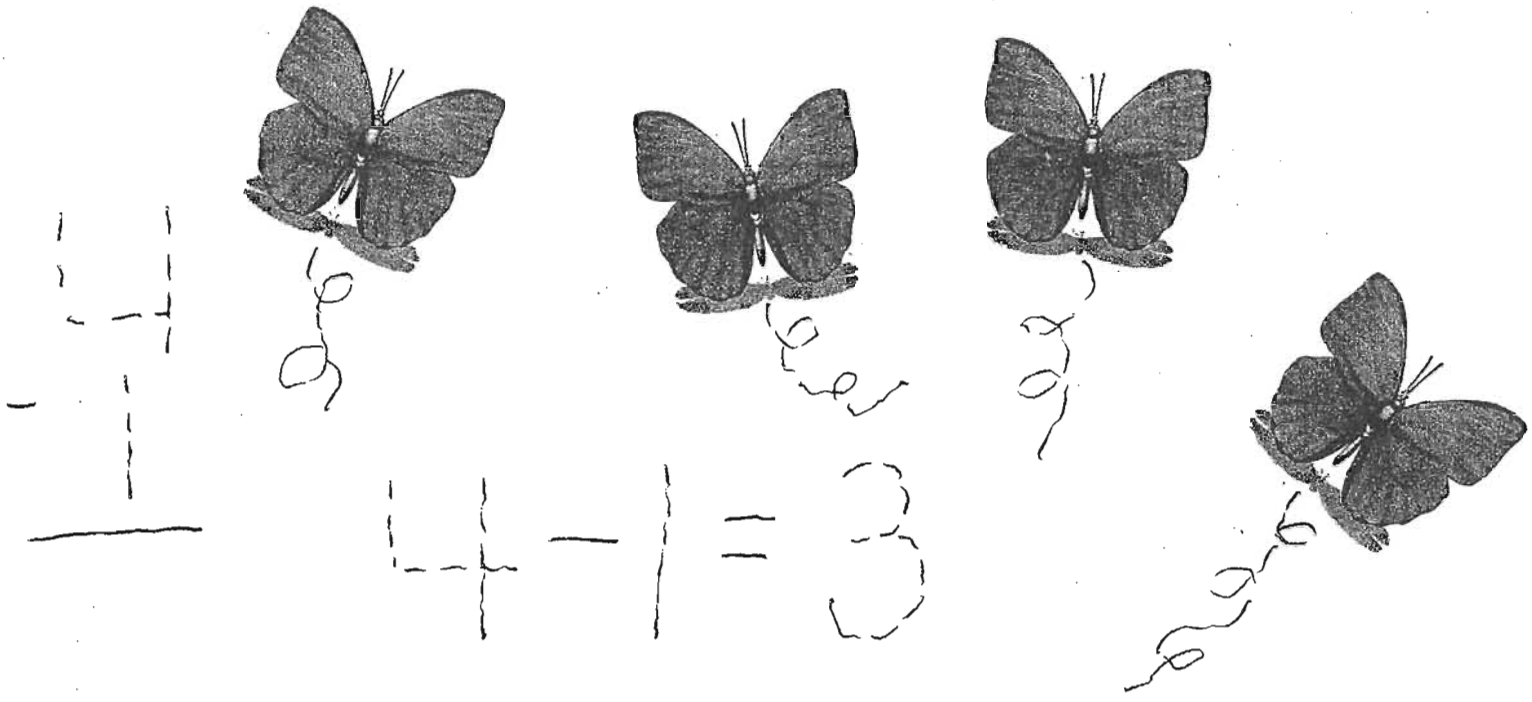

4 butterflies flying in the garden. One took off.
That left 3 butterflies flying in the garden.

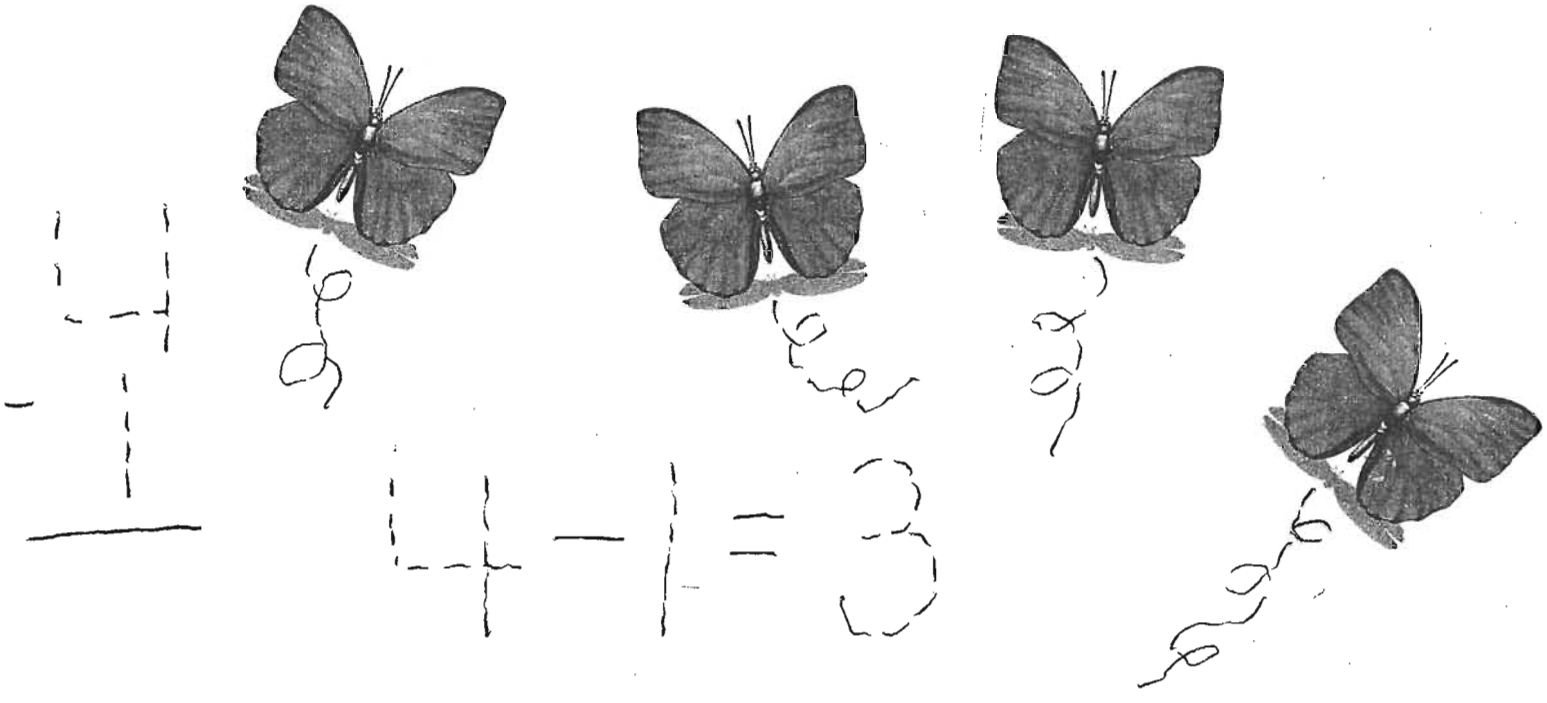

4 butterflies flying in the garden. One took off.
That left 3 butterflies flying in the garden.

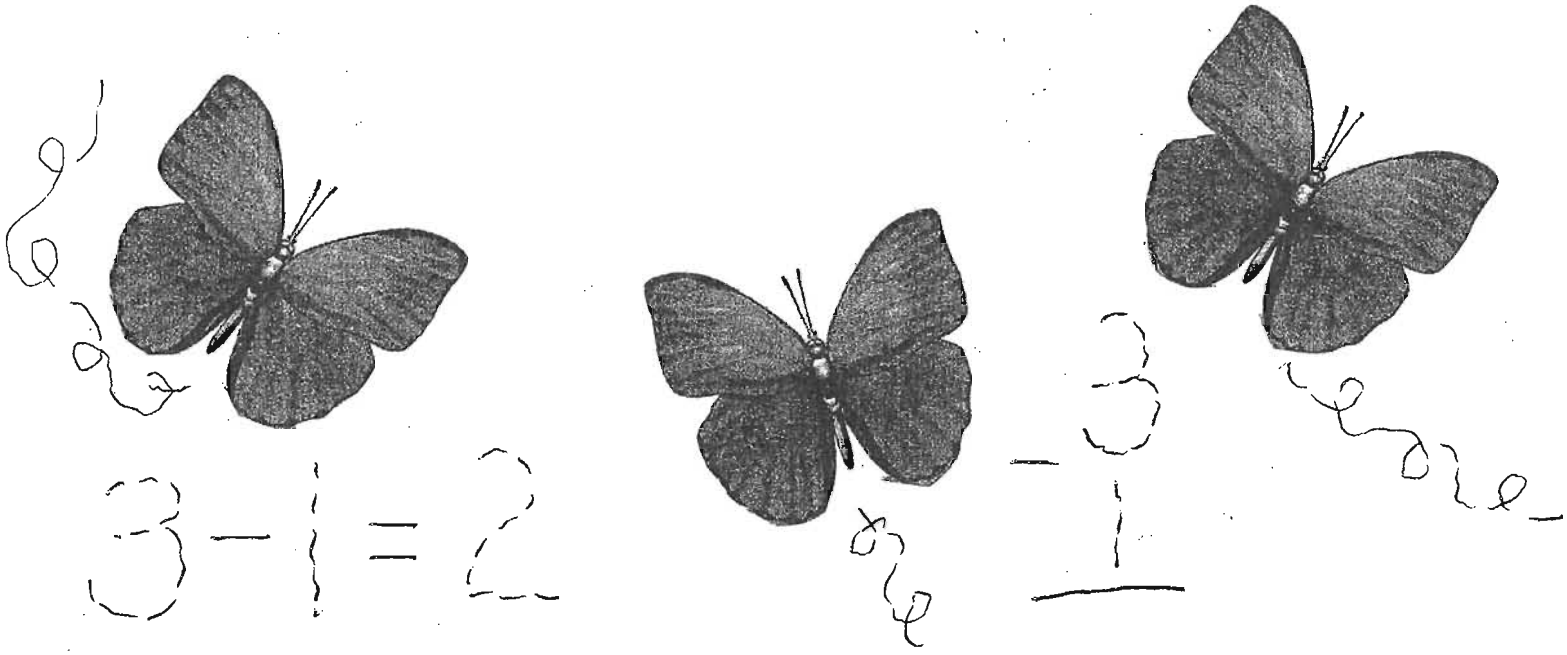

3 butterflies flying in the garden. One took off.
That left 2 butterflies flying in the garden.

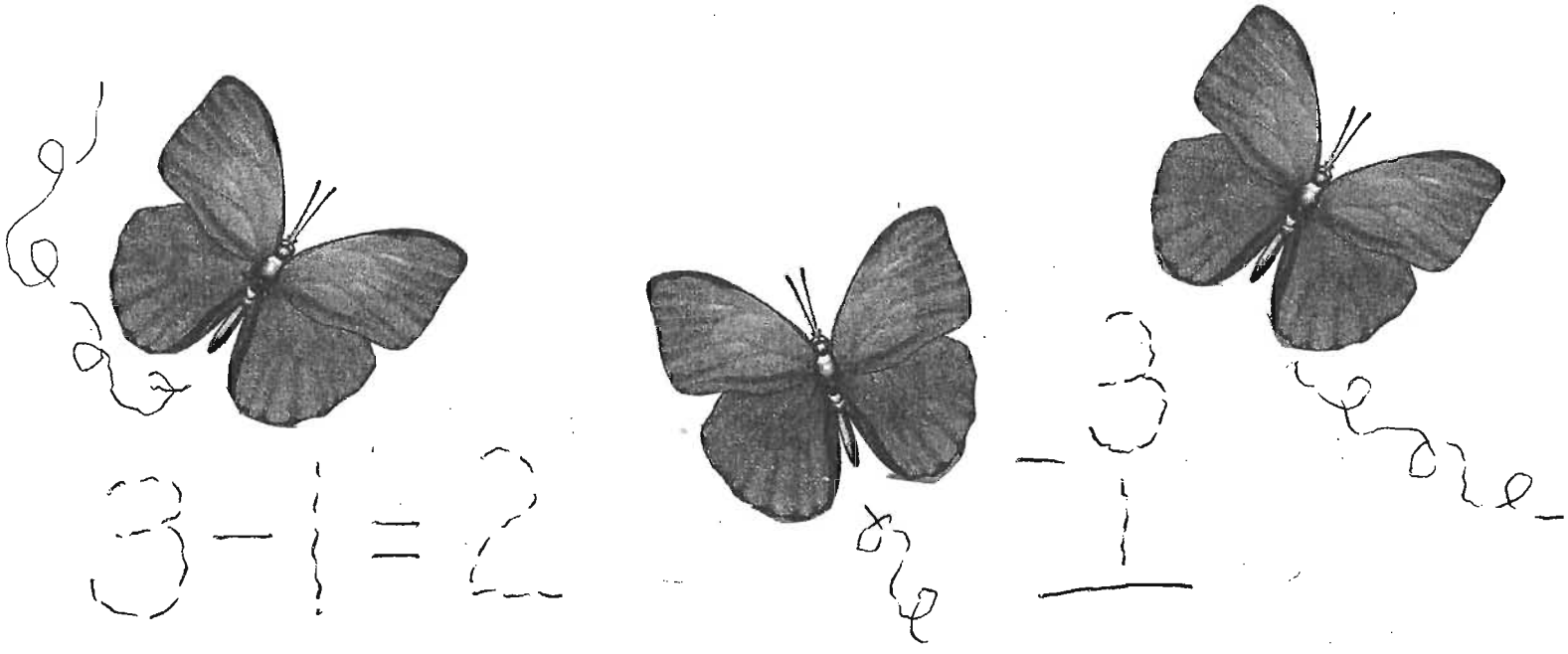

3 butterflies flying in the garden. One took off.
That left 2 butterflies flying in the garden.

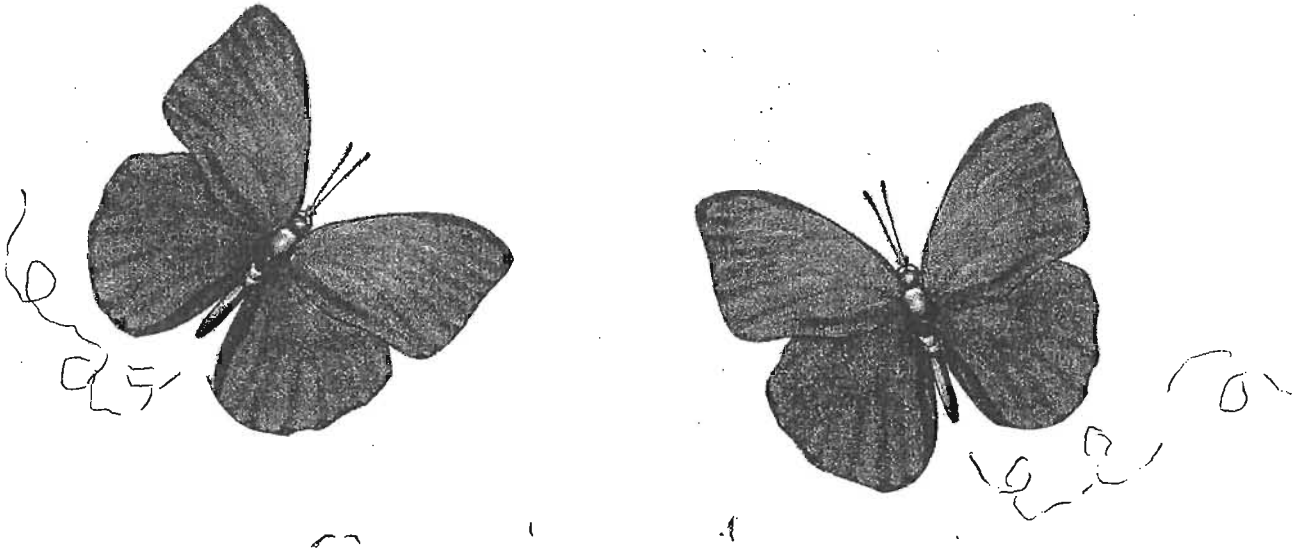

2 butterflies flying in the garden. One took off.
That left 1 butterfly flying in the garden.

2
− 1

2 − 1 = 1

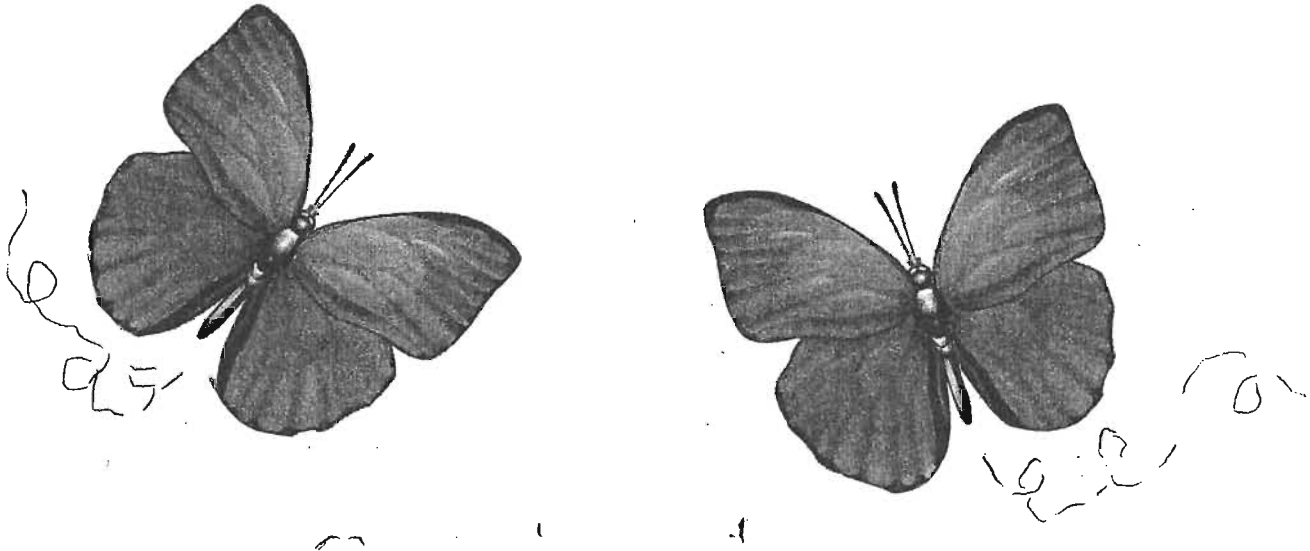

2 butterflies flying in the garden. One took off.
That left 1 butterfly flying in the garden.

2
− 1

2 − 1 = 1

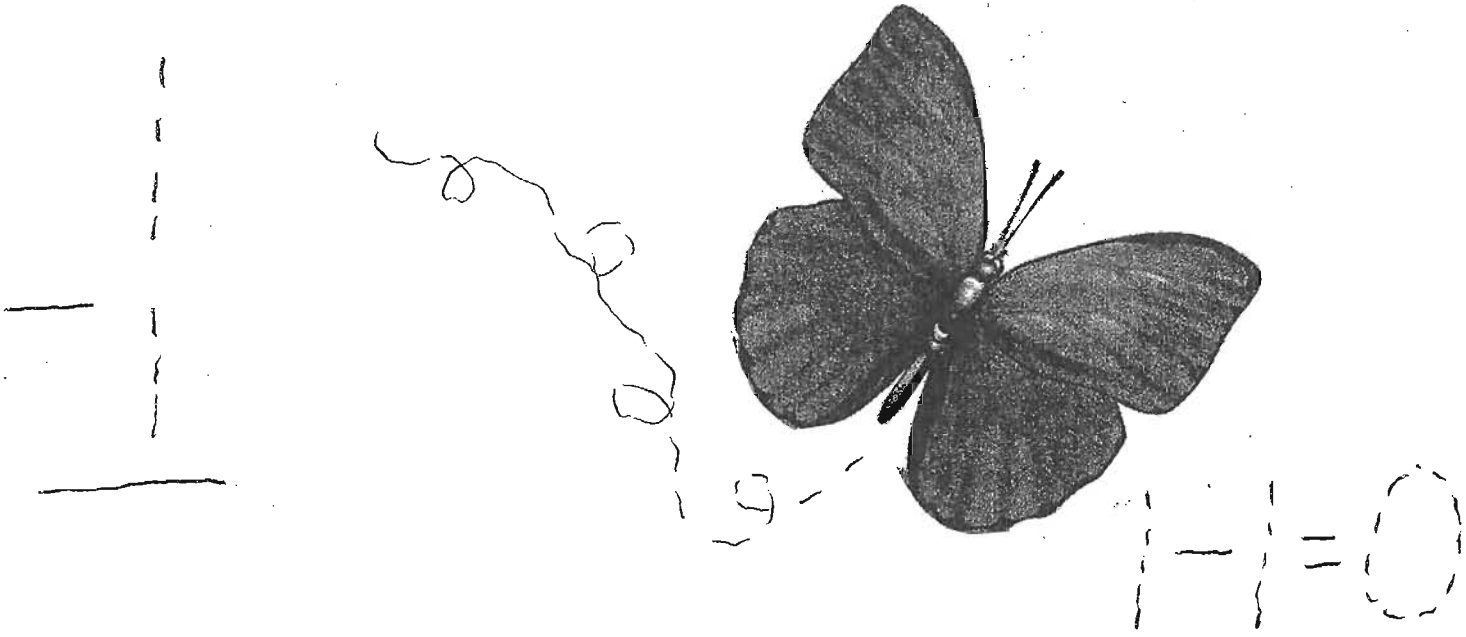

1 butterfly flying in the garden. She took off.
That left 0 butterflies flying in the garden.
Where have they all gone?

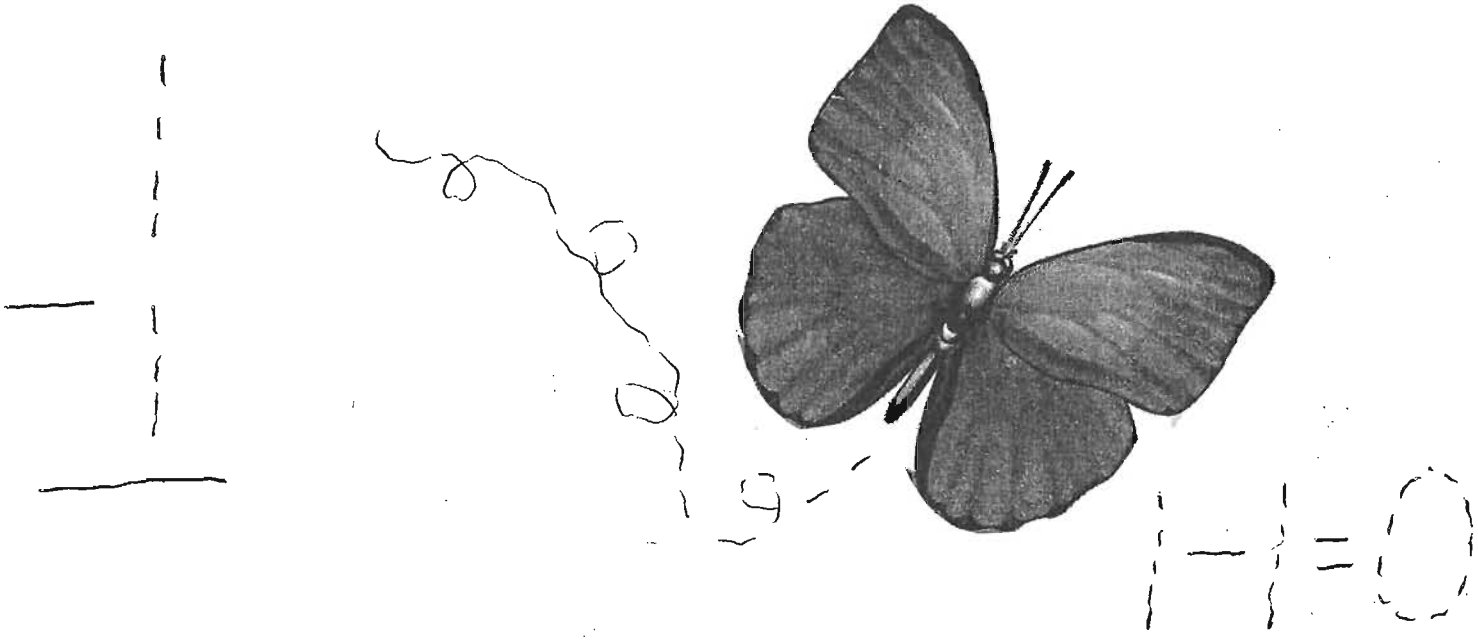

1 butterfly flying in the garden. She took off.
That left 0 butterflies flying in the garden.
Where have they all gone?

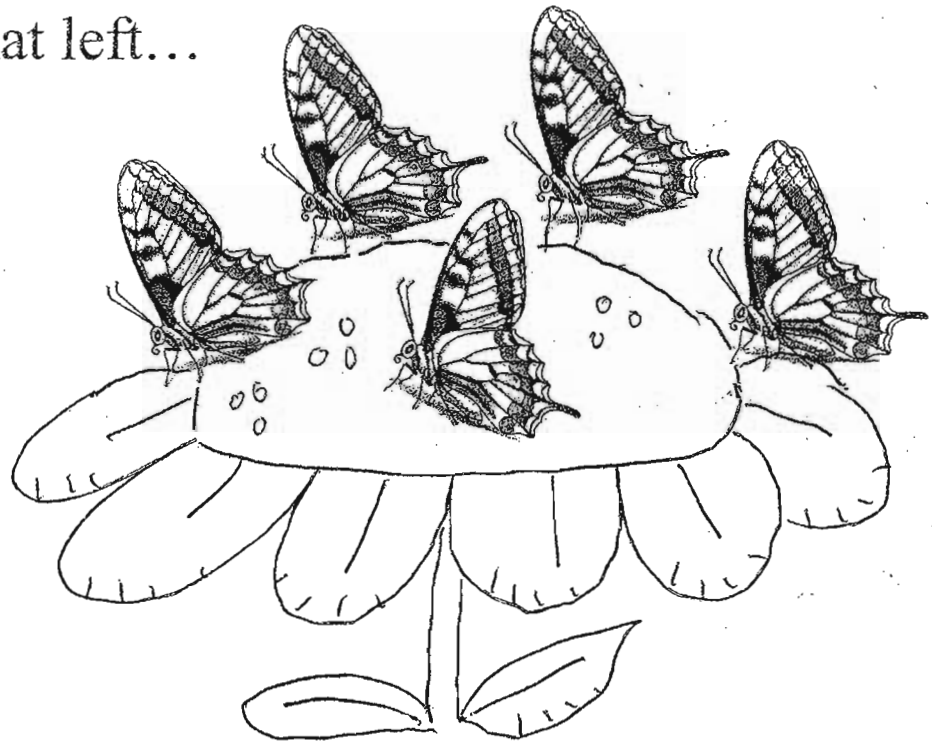

To rest and sip nectar with their proboscis.
5 butterflies sipping nectar on a flower.
One took off.
That left…

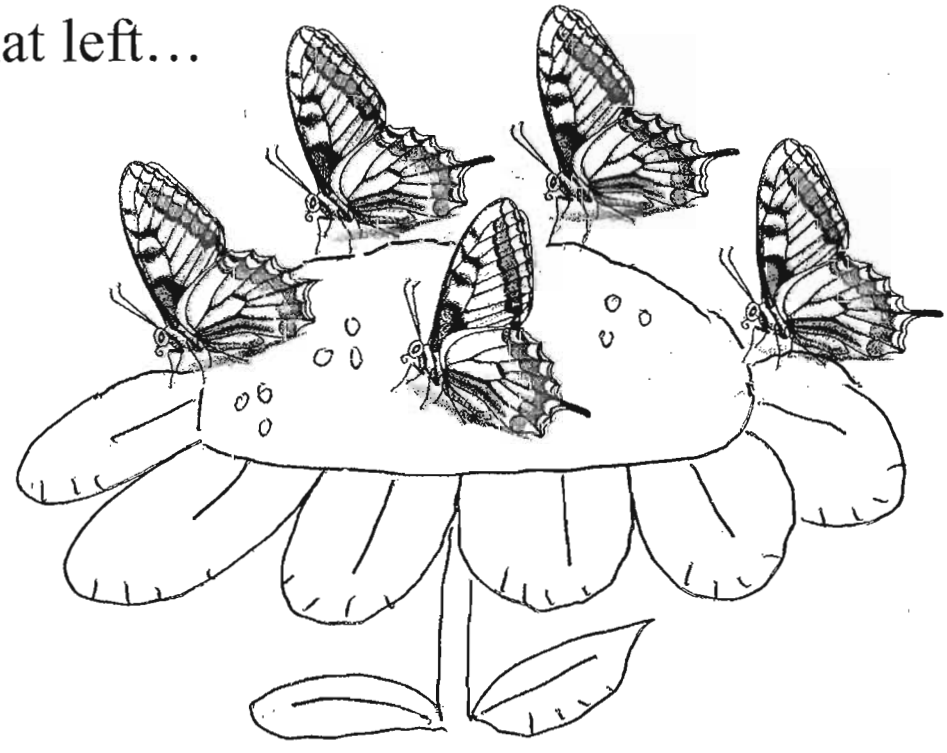

To rest and sip nectar with their proboscis.
5 butterflies sipping nectar on a flower.
One took off.
That left…