Seasonal 100/120 Charts

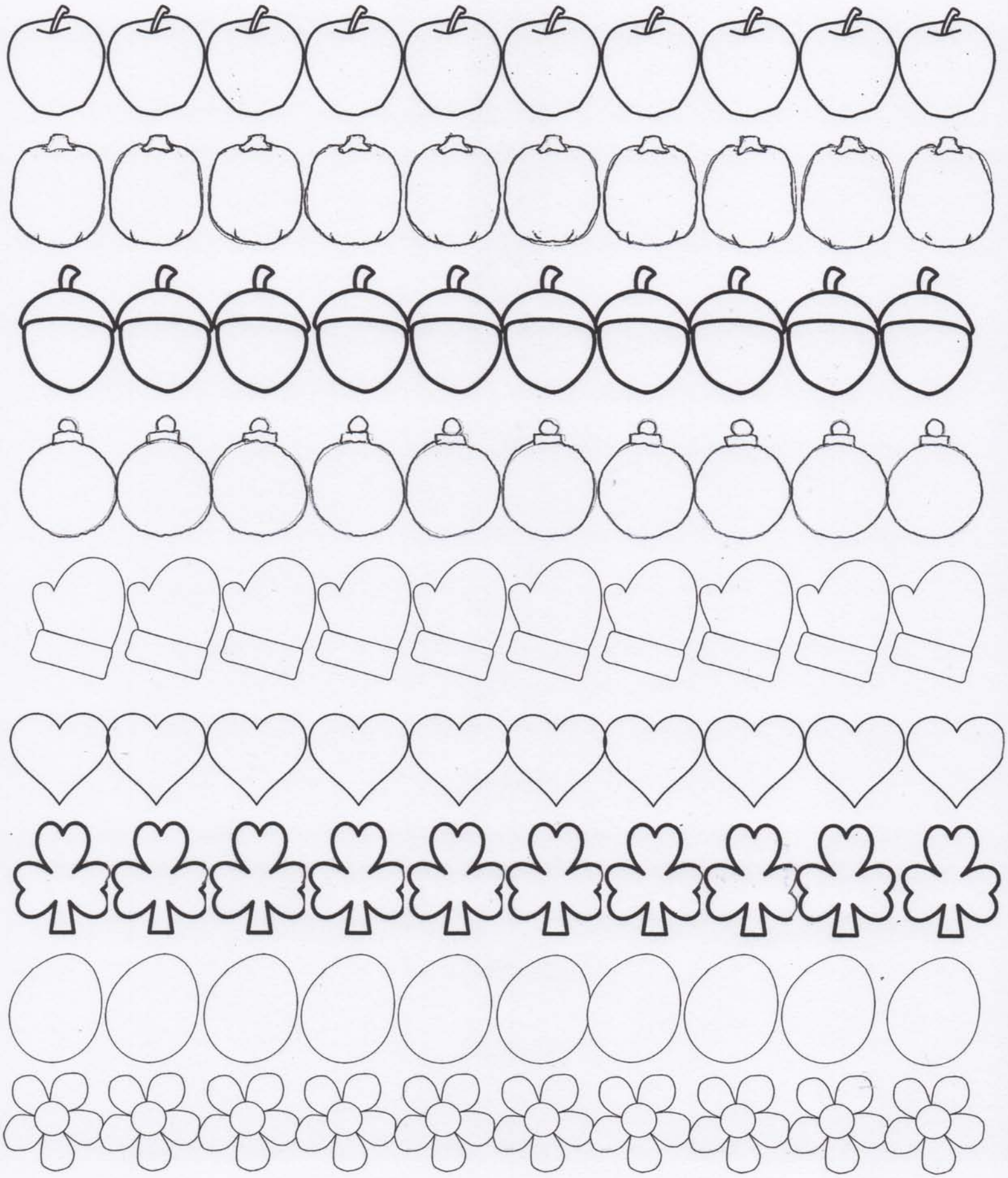

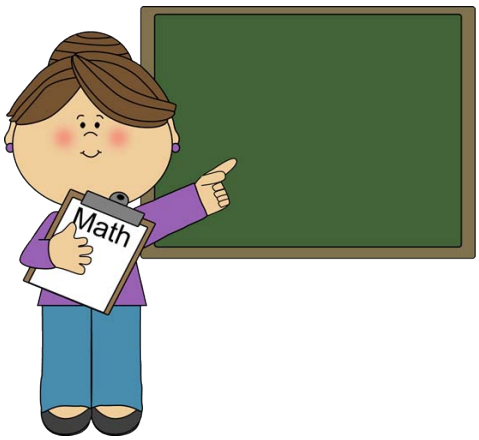

Counting To 100 or 120

Seasonal Number Grids

Common Core State Standards: K.CC.1, 1.NBT.1

I've designed 10 different 100/120 charts that are themed to the month. Run them off and have students practice writing to 100 or 120 each month.

If your standard is to count to 100 simply run off the 1st page. If your standard is to count to 120, then run off the extra strips and have students staple their strip to the back of page one.

You can also play games with the strips.

Make a master template with the numbers written in.

Laminate and then cut them into strips of 10 so you can play ***"I Have; Who Has?"*** i.e ***"I have apple strip 1-10; who has the next strip?"***

To cover yet another standard, have students take a strip out of the bag. When they are called upon, they give the number that their strip starts with and everyone starts counting +10 from that beginning number.

Have children cut the strips and then glue them into one long consecutive strip. Have them guess-timate how long their strip will be and then have students measure their strip with a ruler.

I've included a measuring data worksheet for this.

Because the last number in each line is a 10's number, have students write those in red. This will make it easy to review counting by 10's to 100 as well.

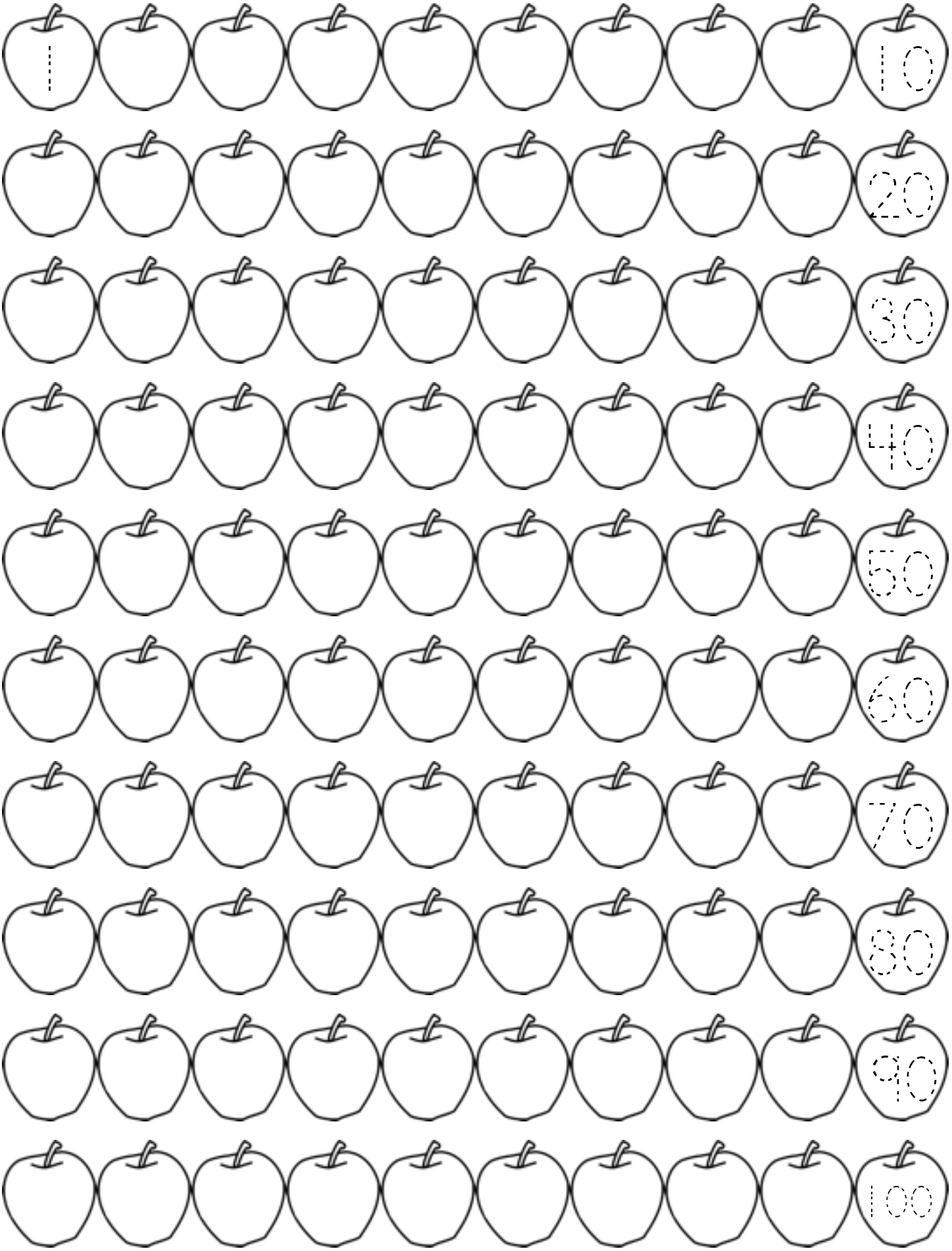

Write in the numbers from 1 to 100.

cTeachWithMe.com

Write in the numbers from 1 to 100.

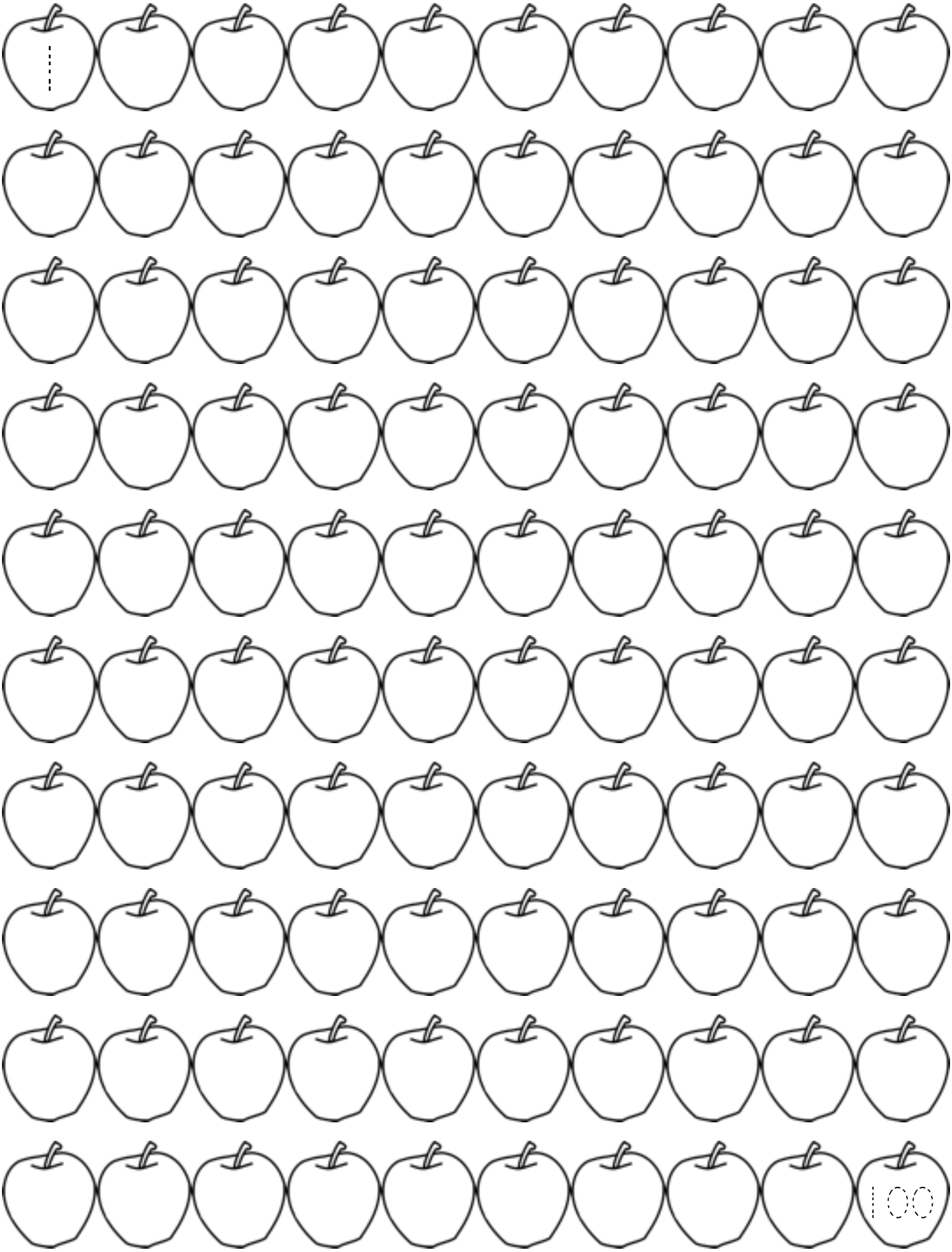

cTeachWithMe.com

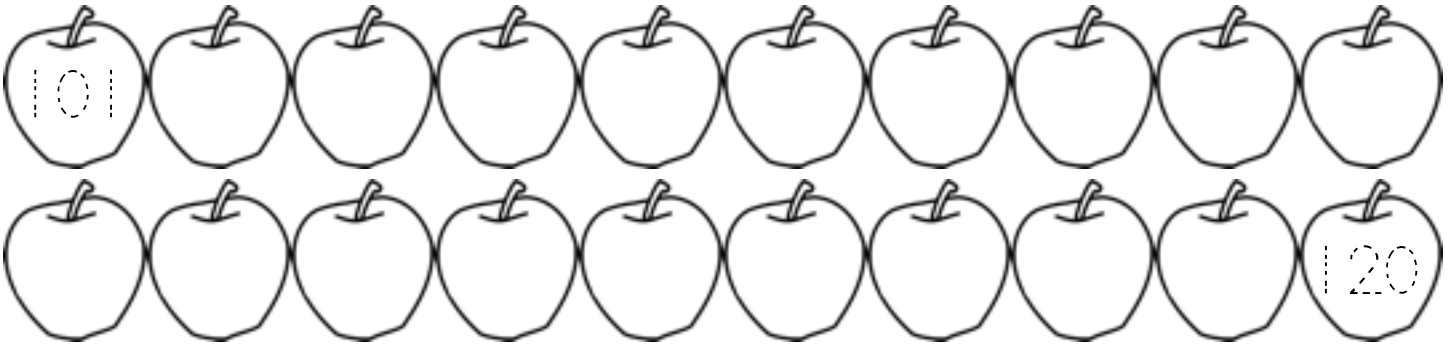

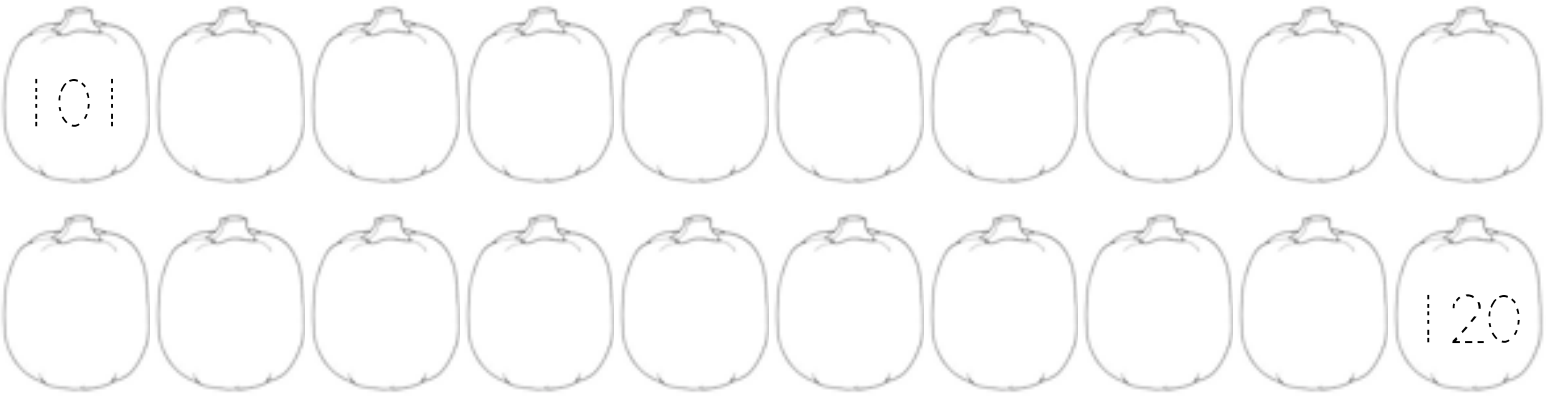

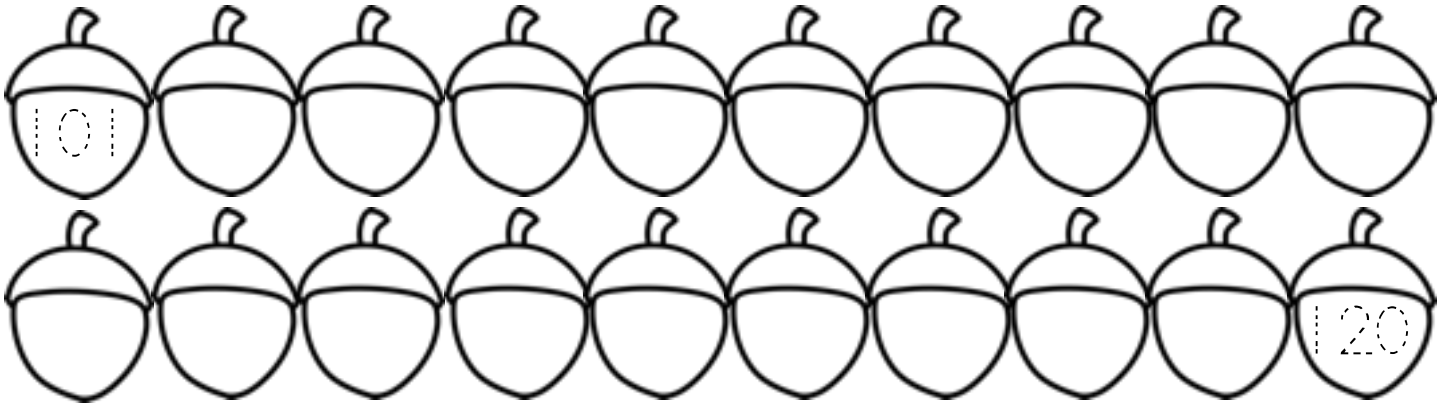

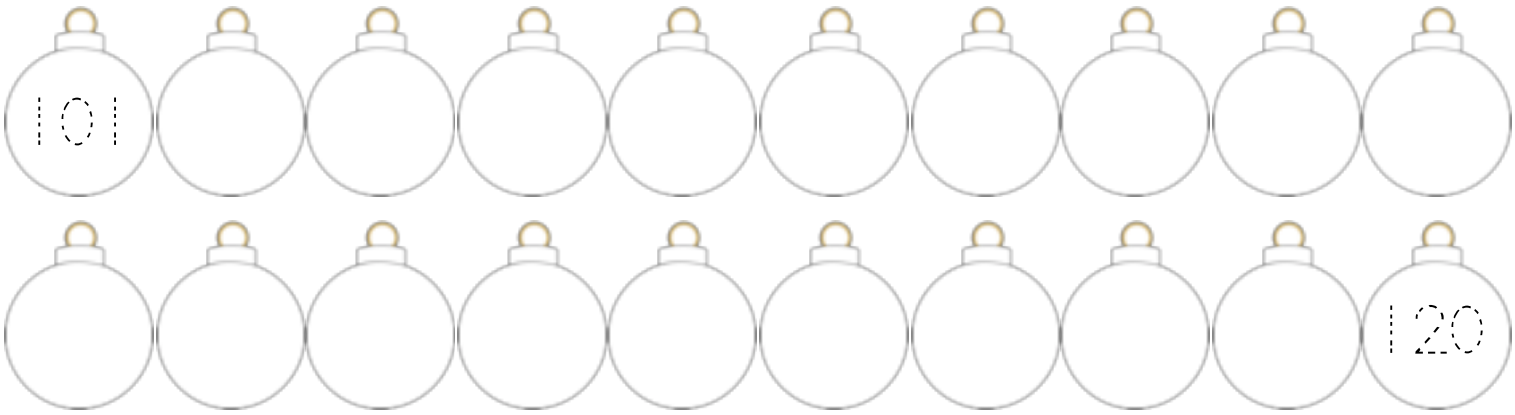

TeachWithMe.com

If your standard is counting to 120, run off these strips and have students staple them to the back of their 100 sheet.

Write in the numbers from 1 to 100.

TeachWithMe.com

1									10
									20
									30
									40
									50
									60
									70
									80
									90
									100

Write in the numbers from 1 to 100.

TeachWithMe.com

1

100

Write in the numbers from 1 to 100.

TeachWithMe.com

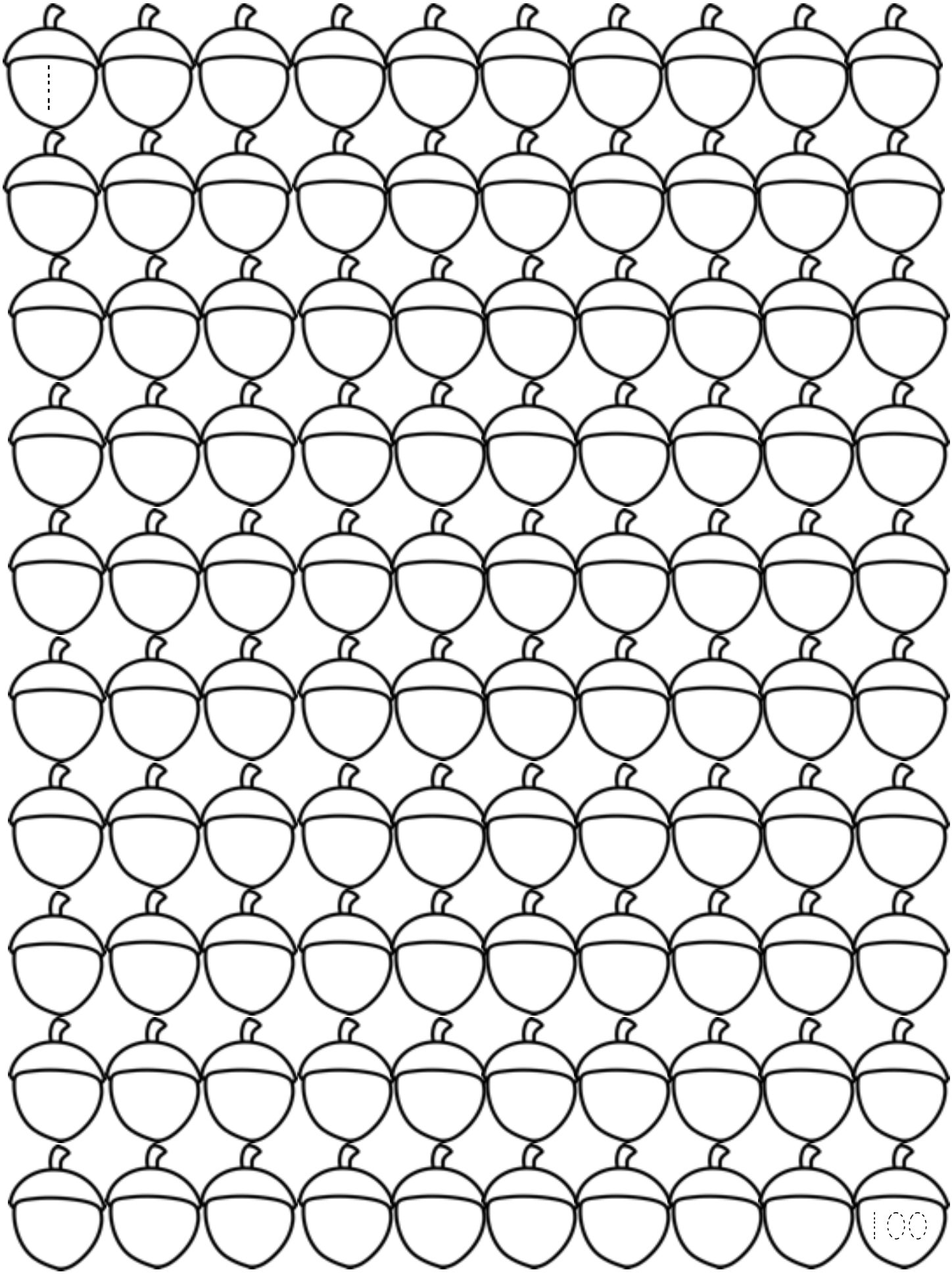

Write in the numbers from 1 to 100.

TeachWithMe.com

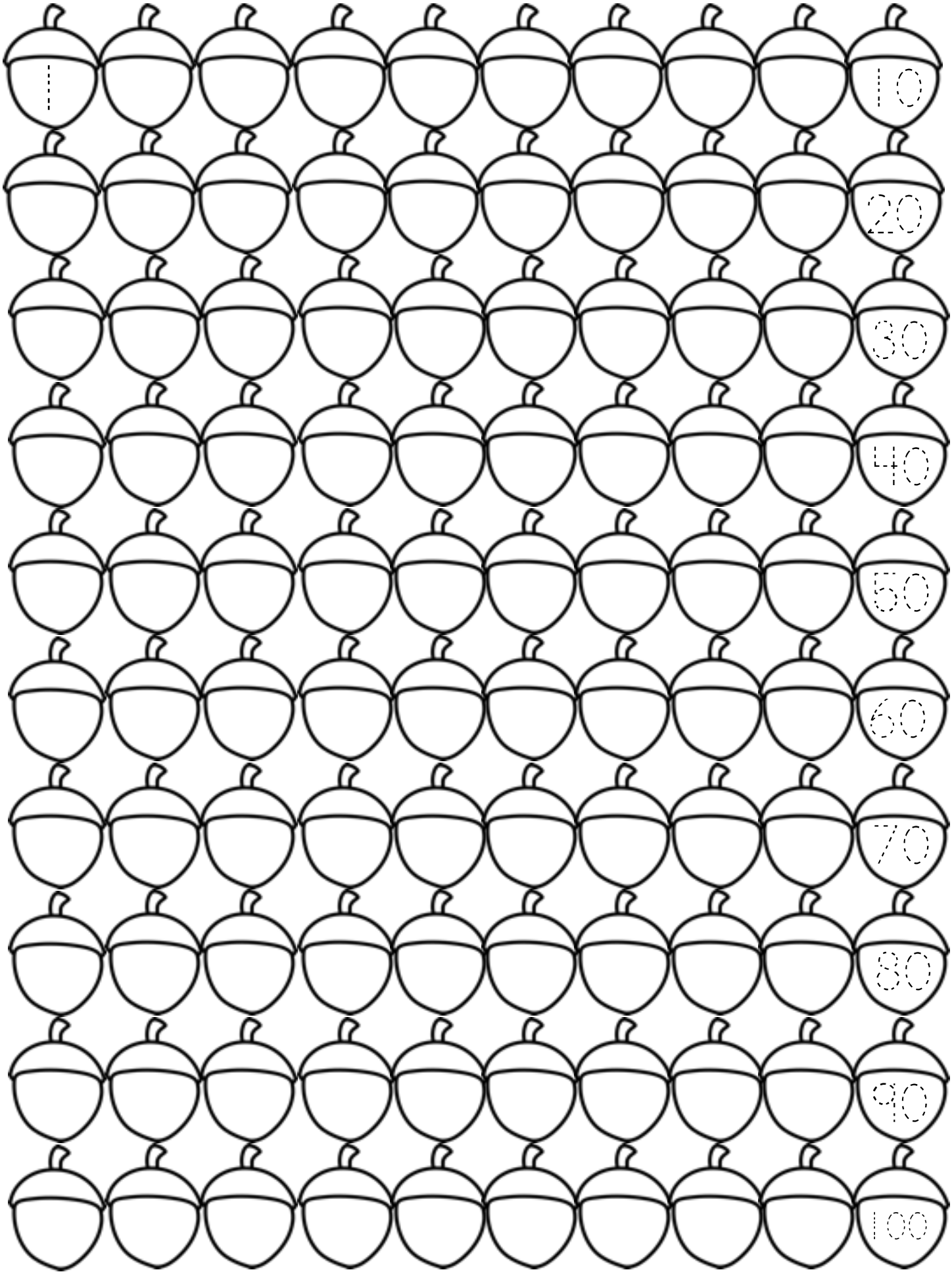

Write in the numbers from 1 to 100.

TeachWithMe.com

1

100

Write in the numbers from 1 to 100.

TeachWithMe.com

1									10
									20
									30
									40
									50
									60
									70
									80
									90
									100

Write in the numbers from 1 to 100.

TeachWithMe.com

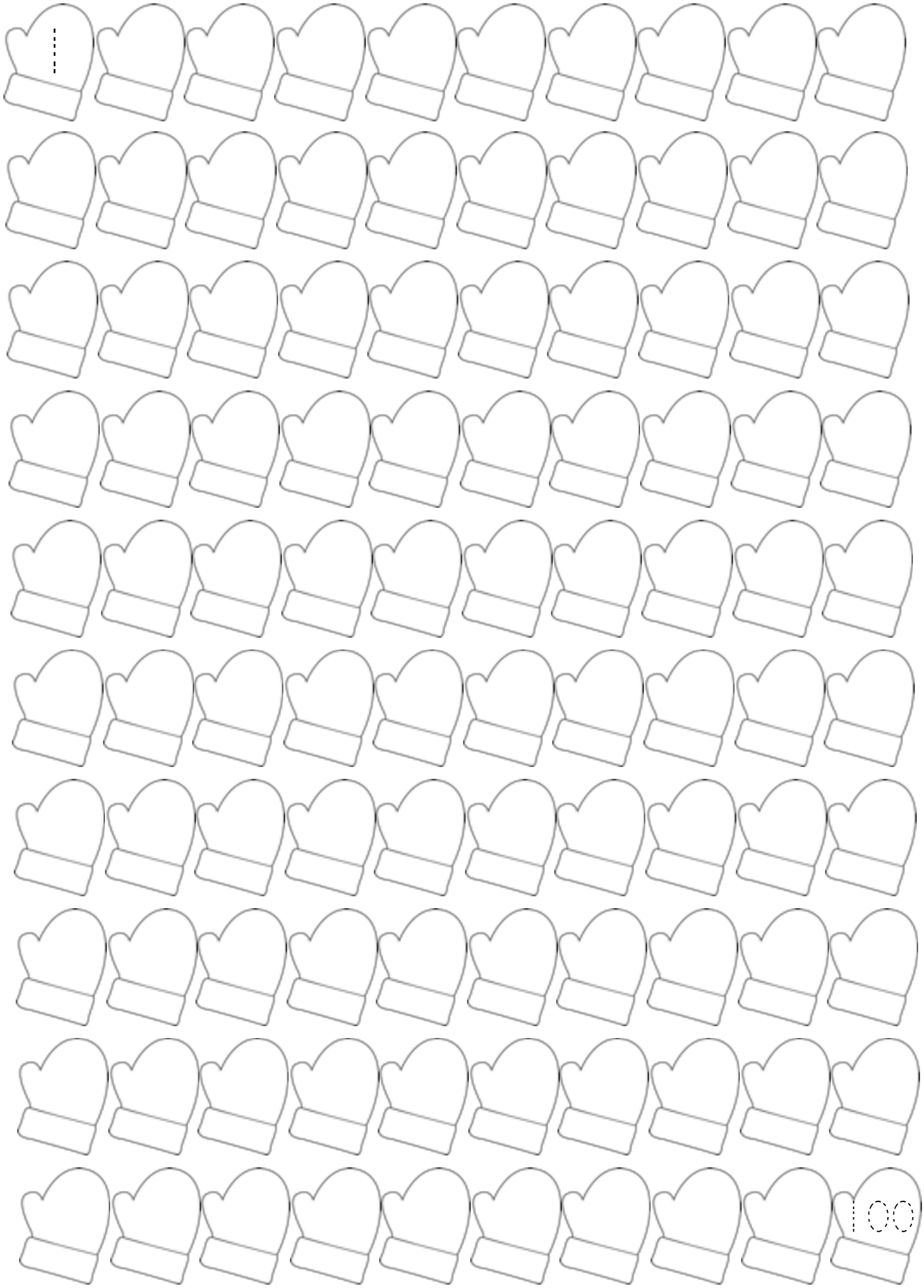

Write in the numbers from 1 to 100.

TeachWithMe.com

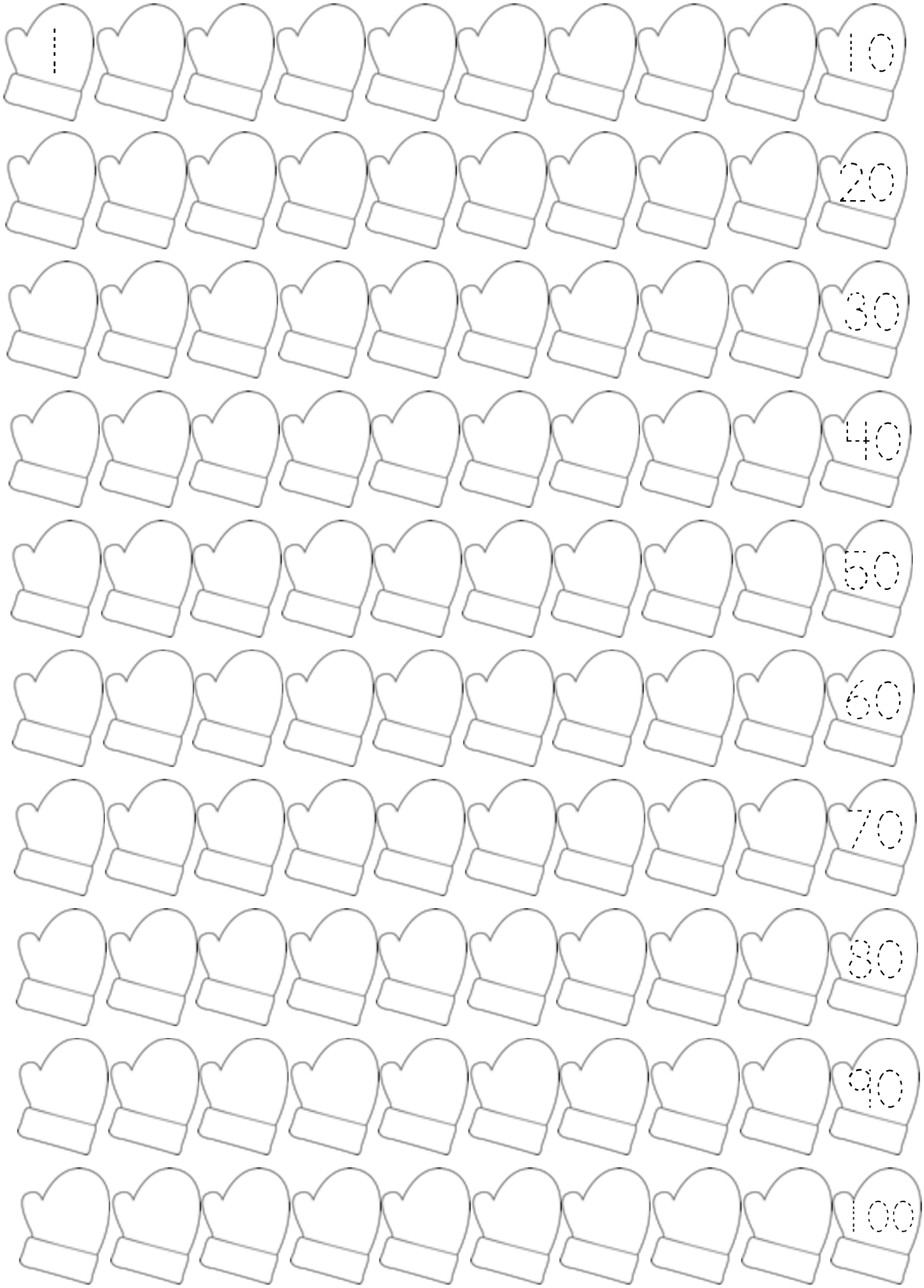

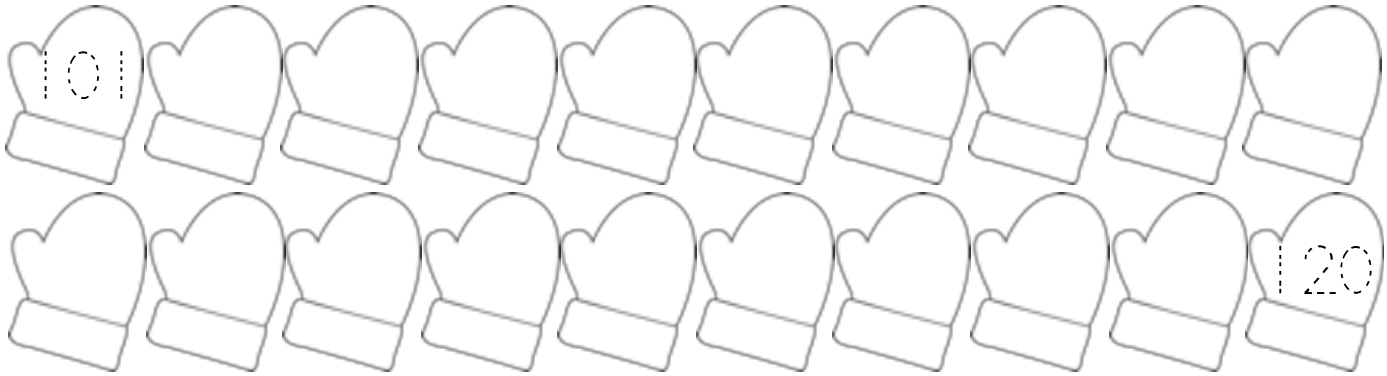

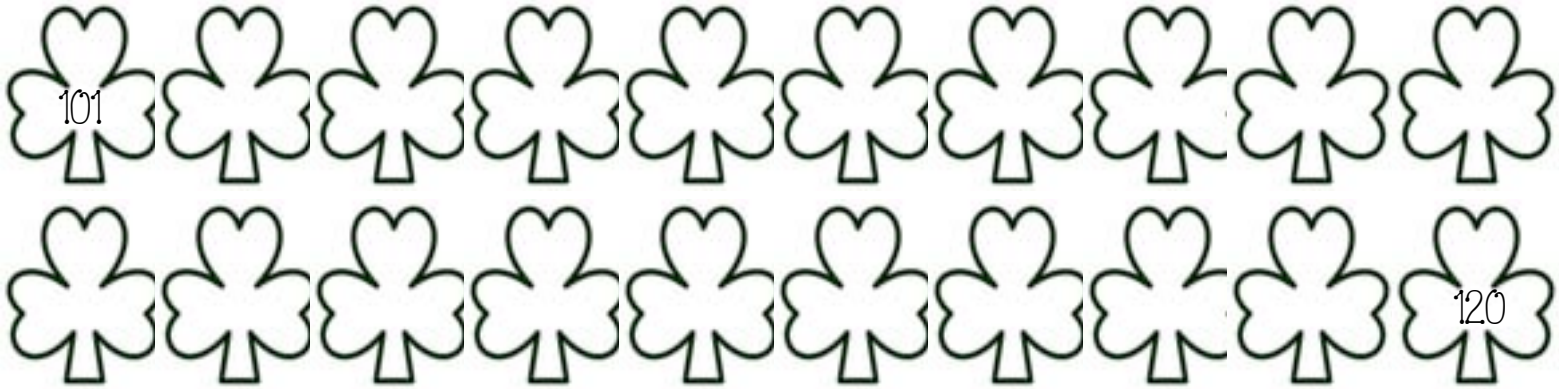

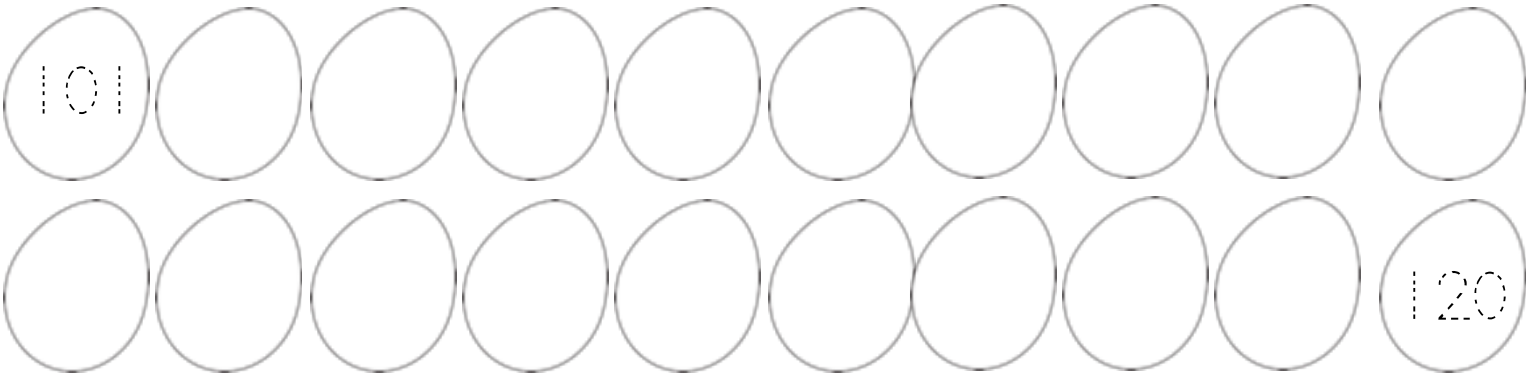

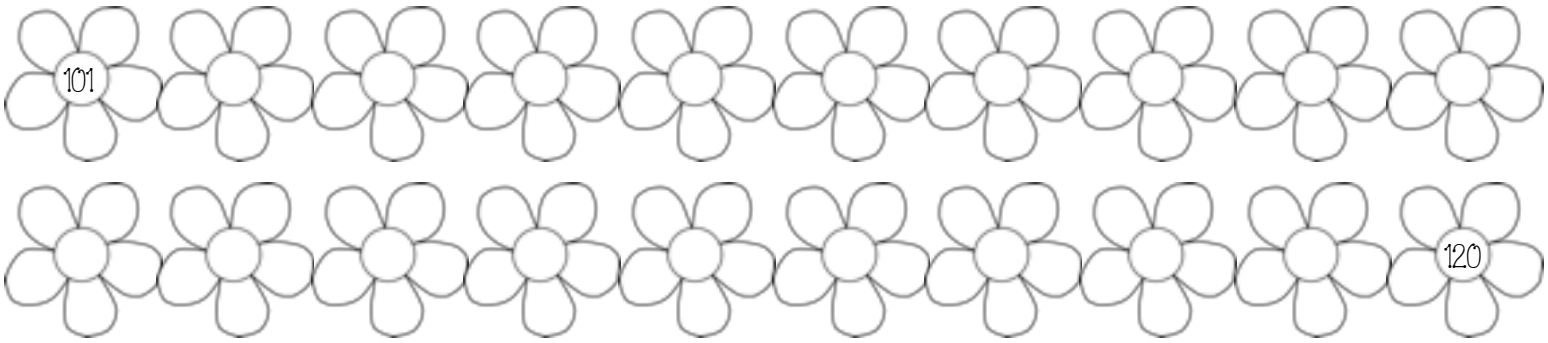

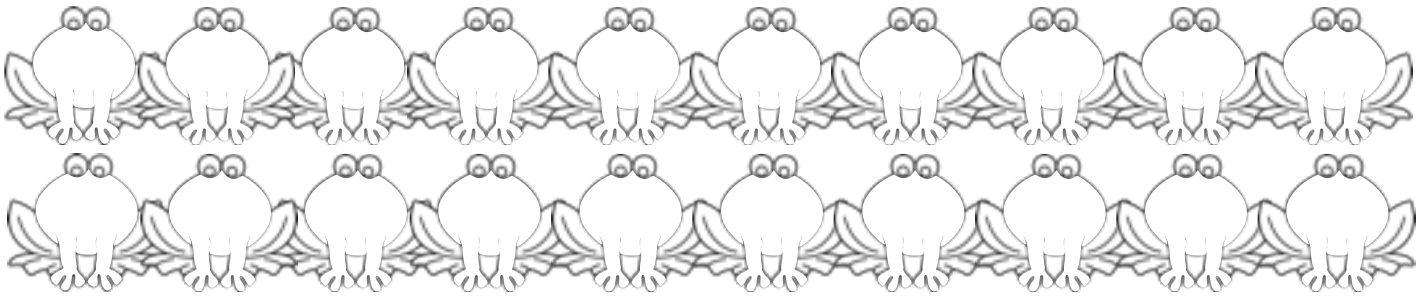

Run off and staple these strips if you want your students to count from 1-120

TeachWithMe.com

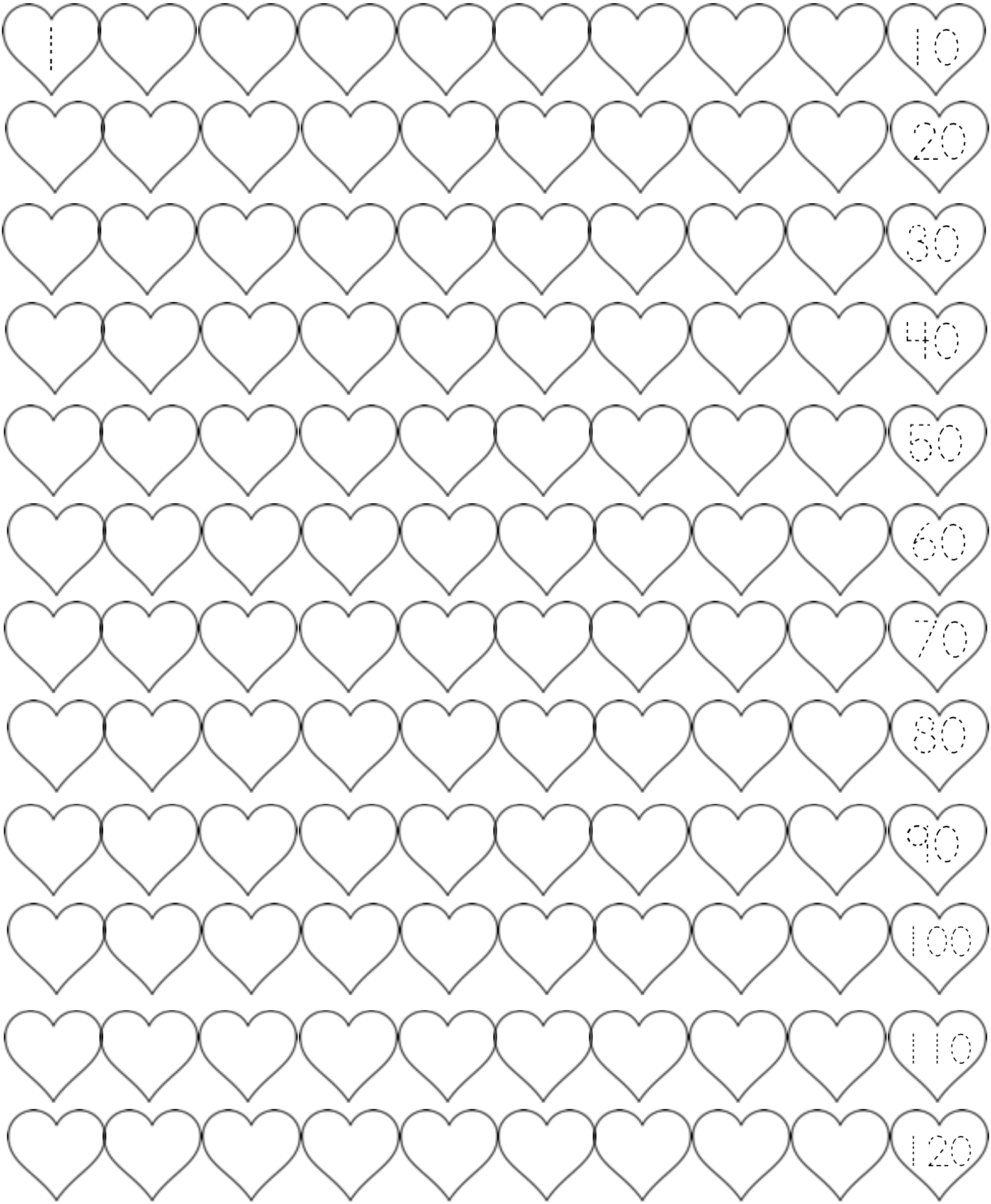

Write in the numbers from 1 to 120.

TeachWithMe.com

TeachWithMe.com

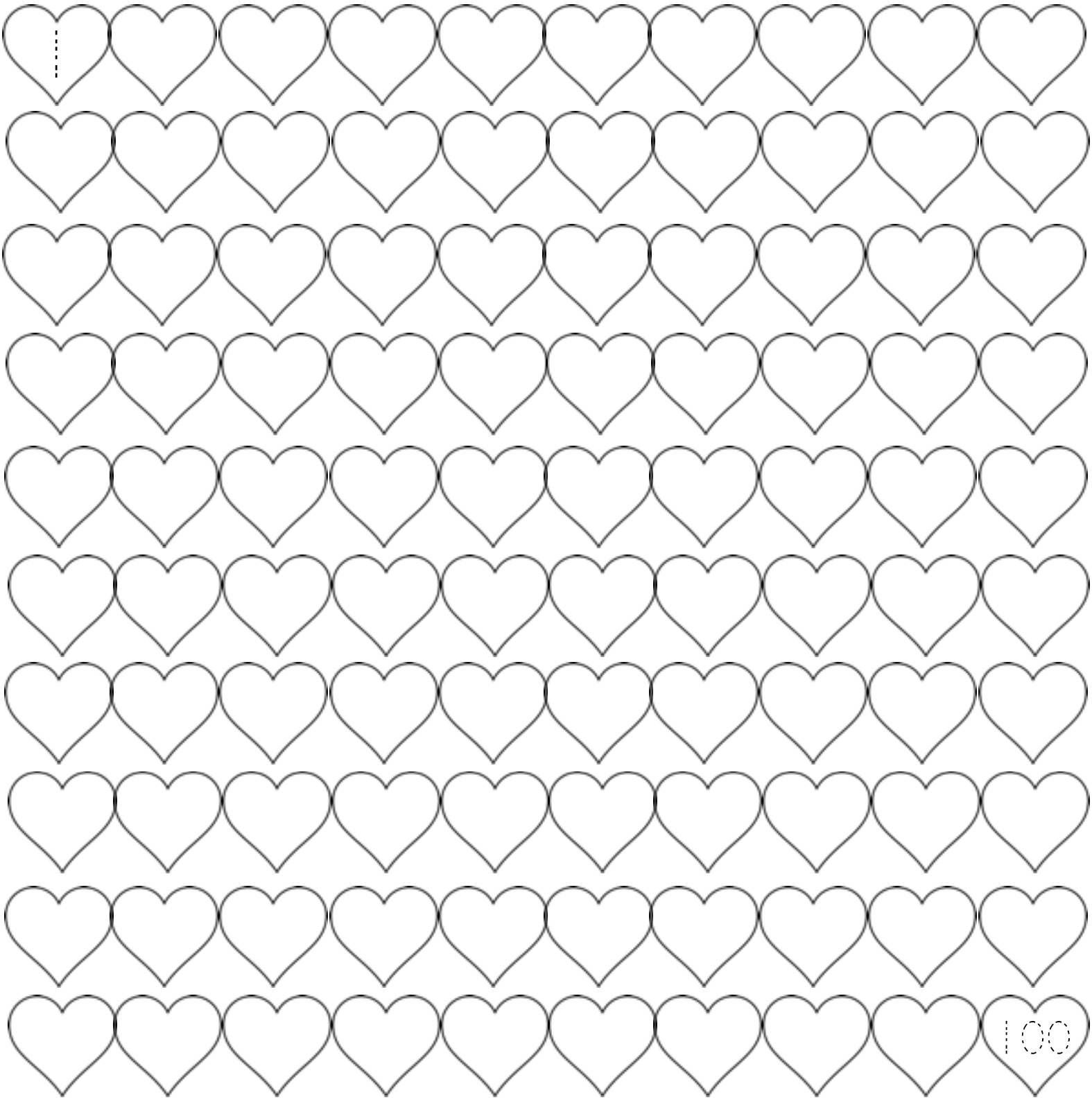

Write in the numbers from 1 to 100.

TeachWithMe.com

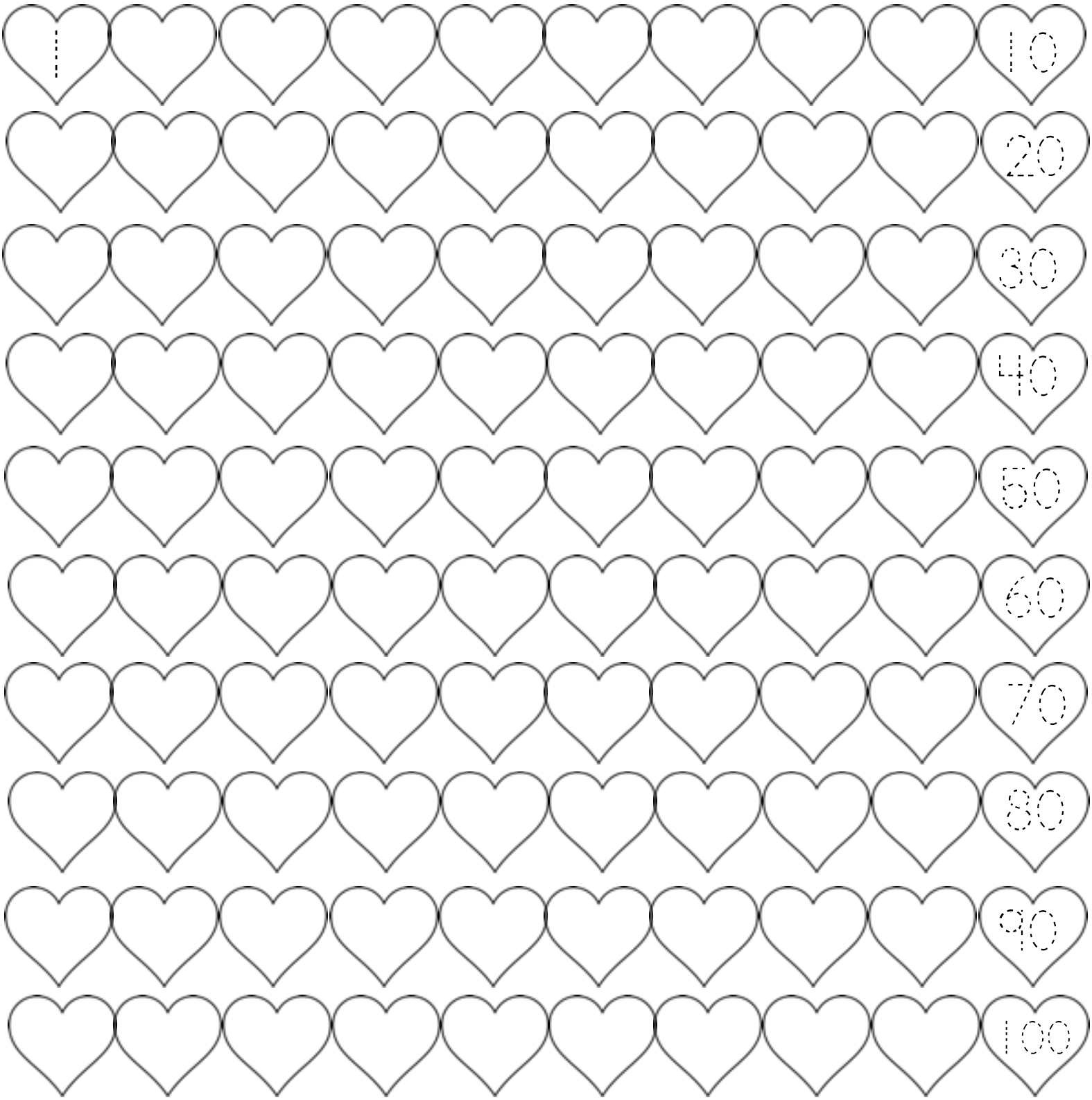

Write in the numbers from 1 to 100.

Write in the numbers from 1 to 100.

TeachWithMe.com

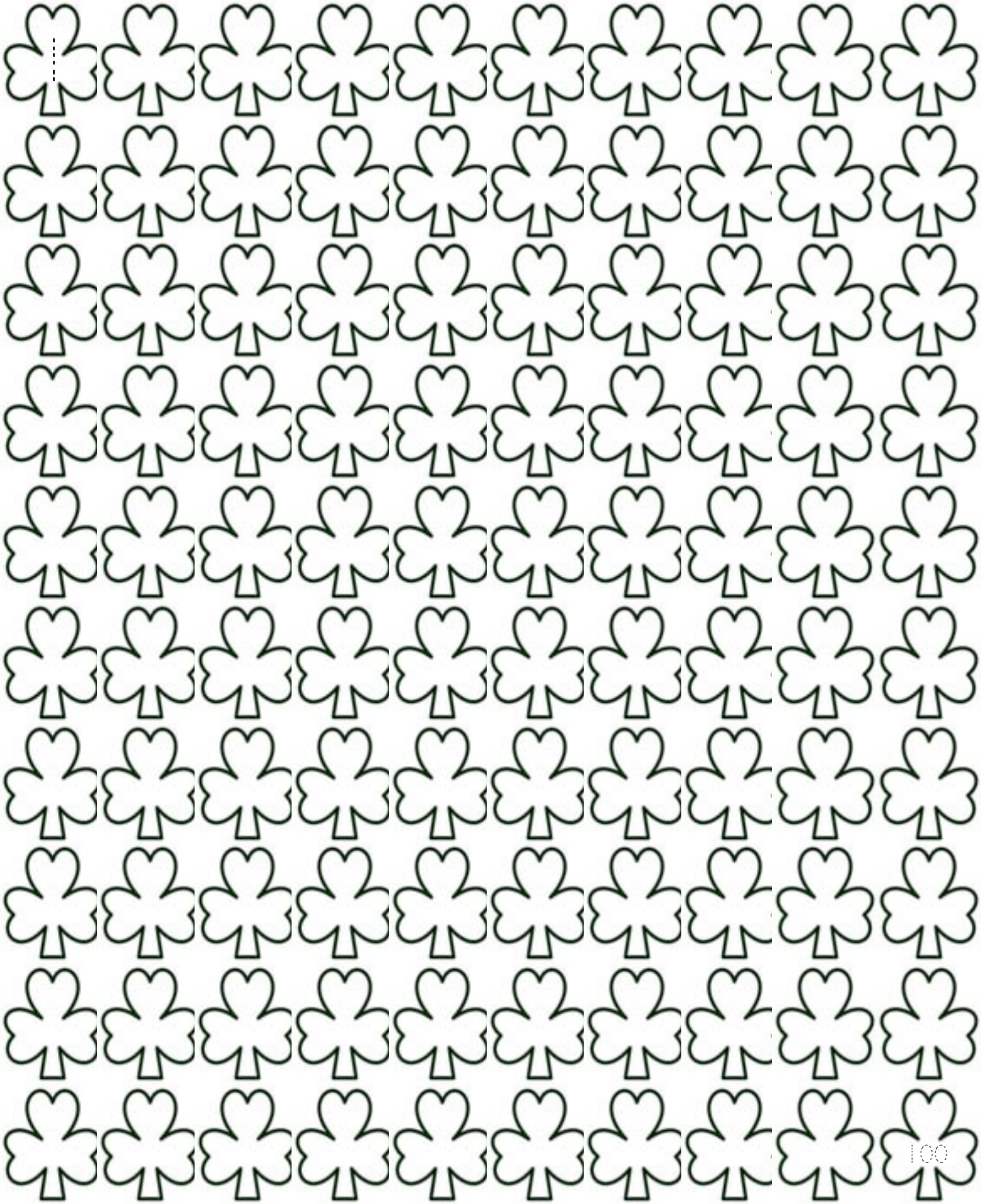

Write in the numbers from 1 to 100.

TeachWithMe.com

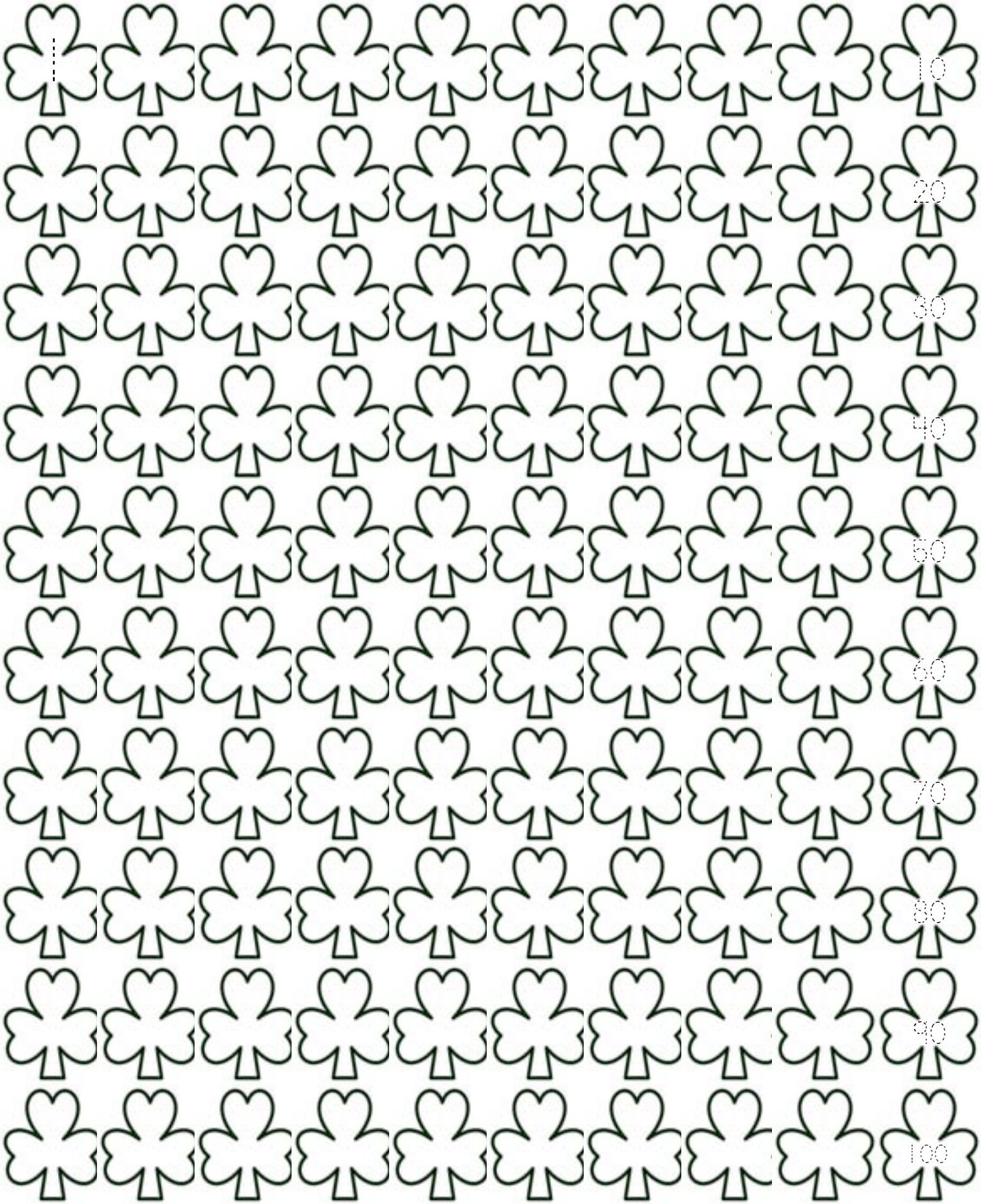

TeachWithMe.com

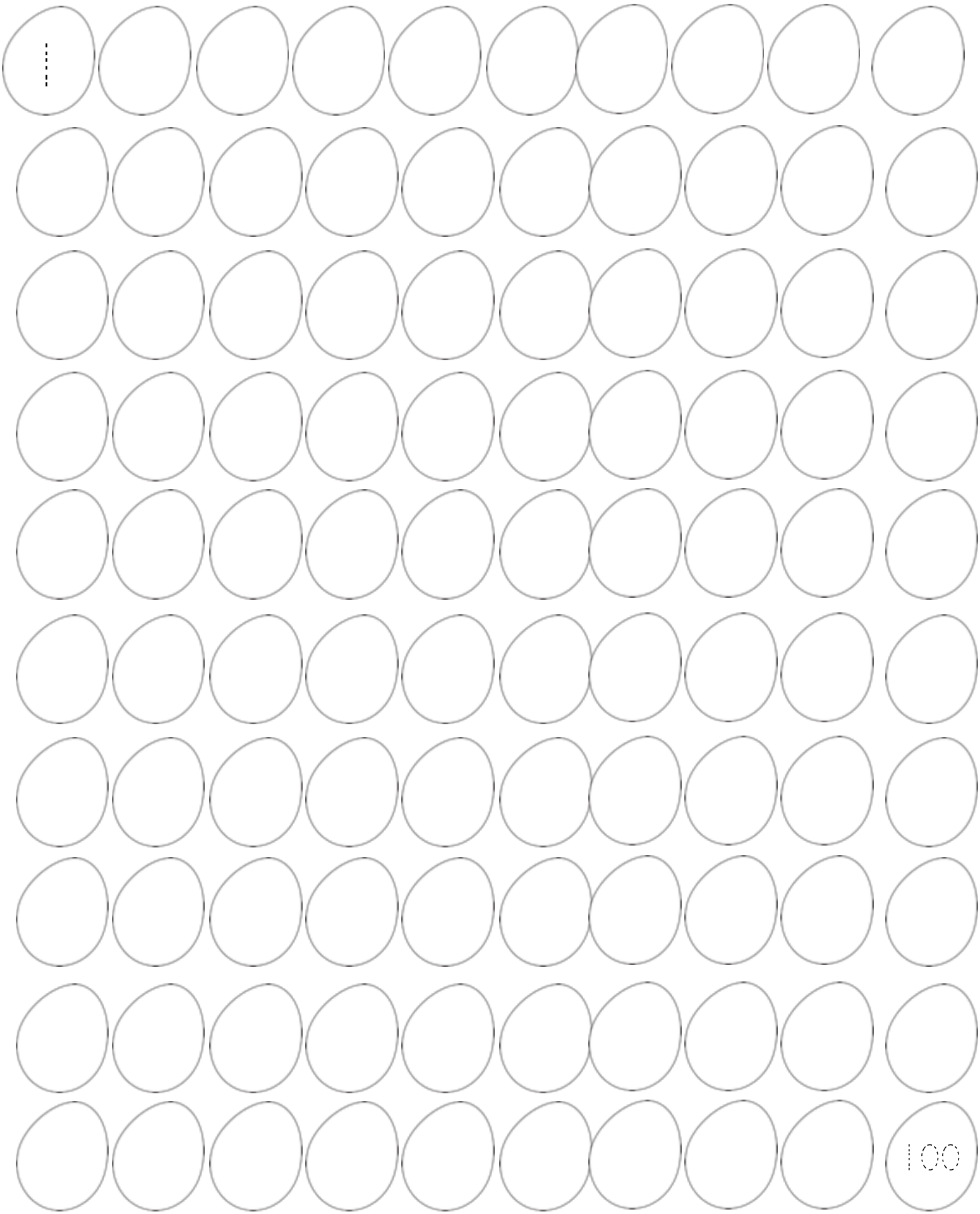

Write in the numbers from 1 to 100.

TeachWithMe.com

Write in the numbers from 1 to 100.

1									10
									20
									30
									40
									50
									60
									70
									80
									90
									100

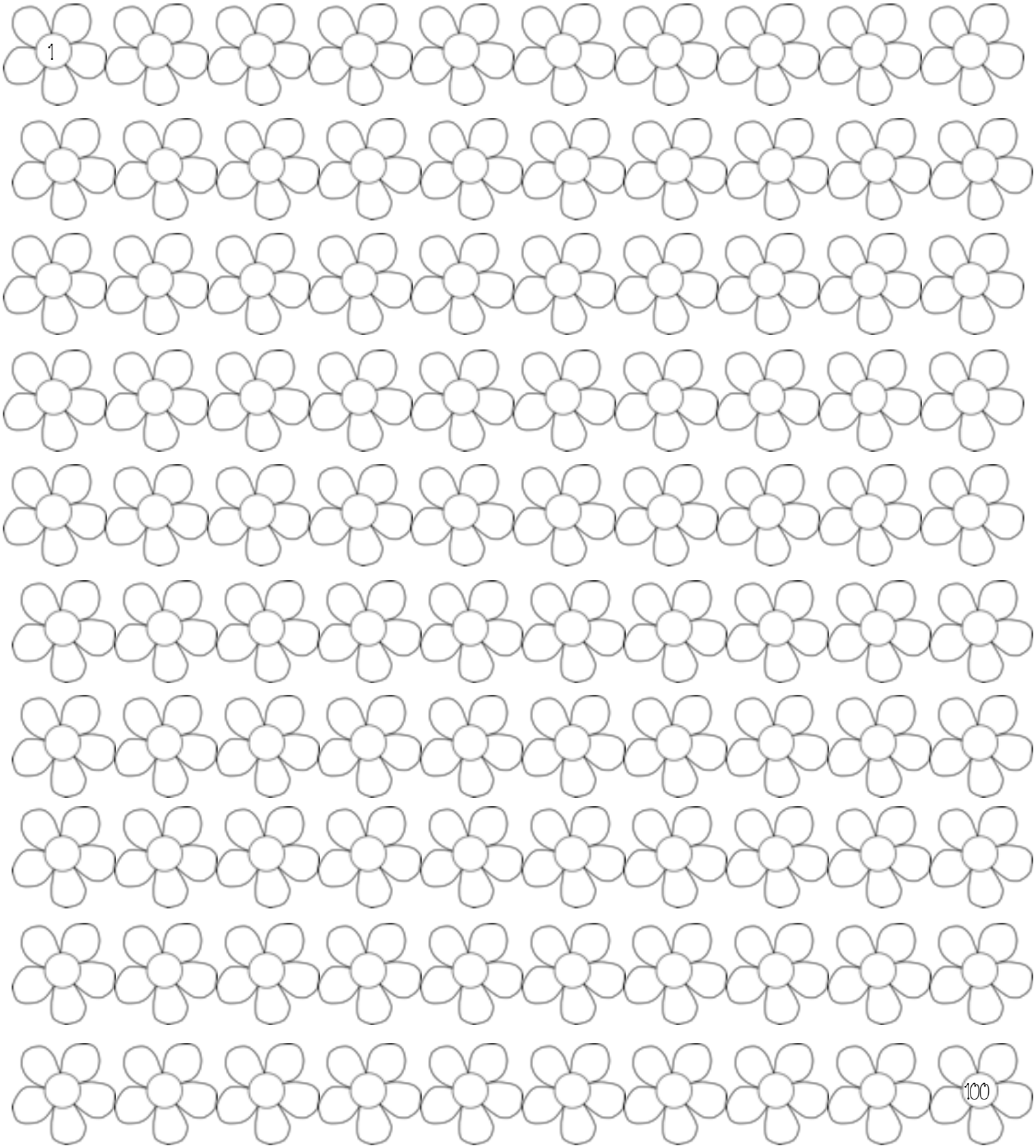

Write in the numbers from 1 to 100.

Write in the numbers from 1 to 100.

TeachWithMe.com

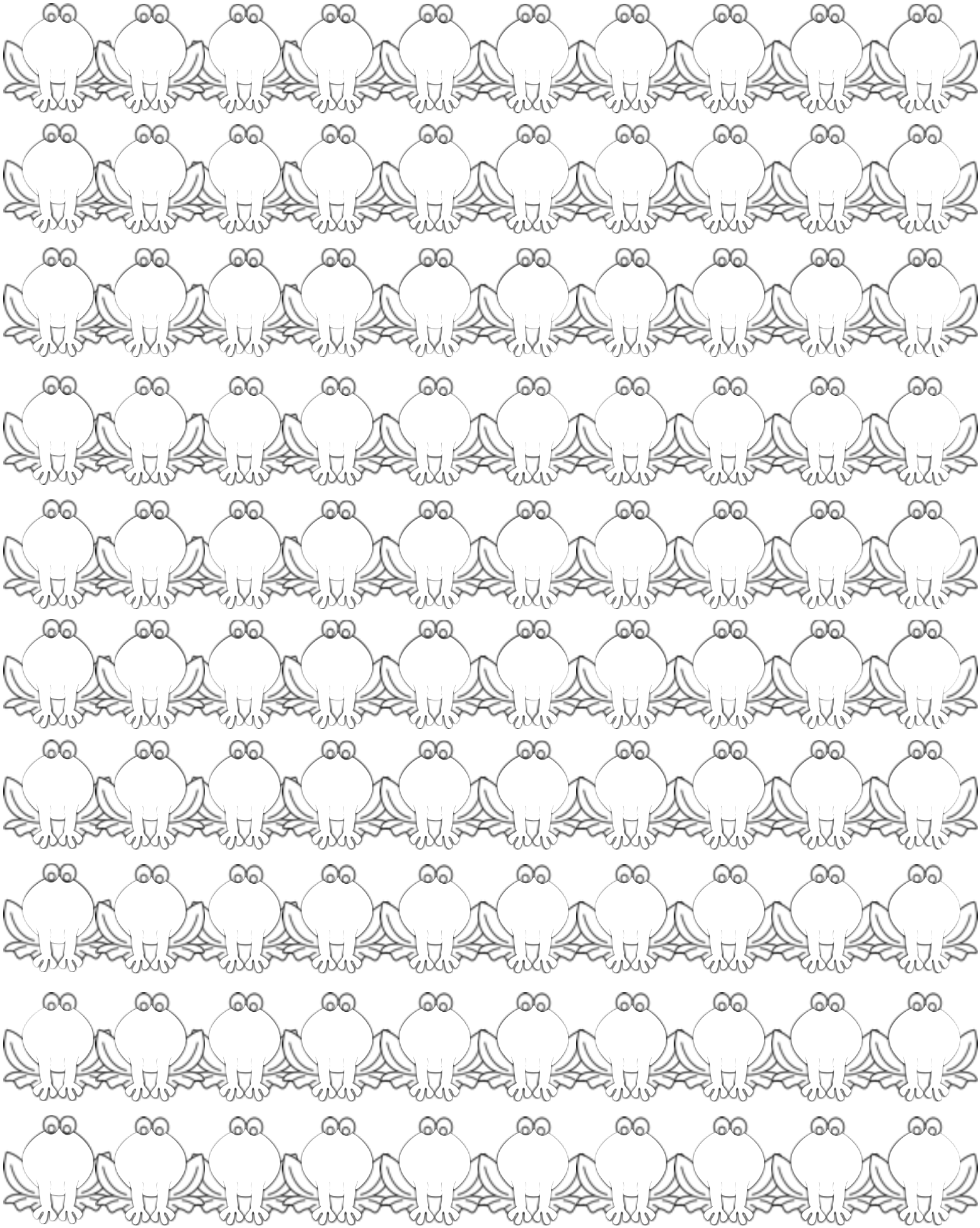